Circle the shape that is different.

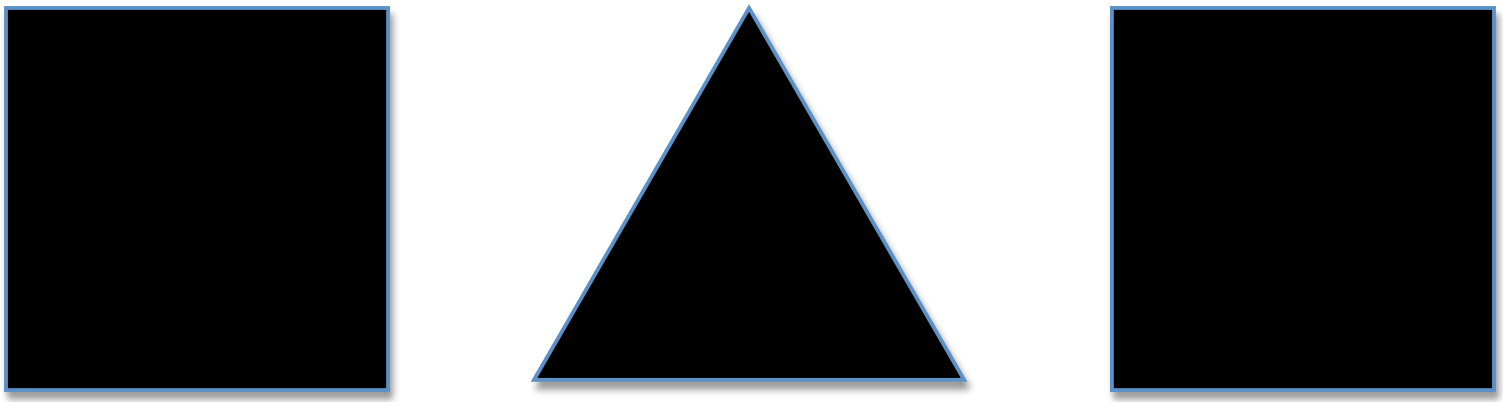

Circle the shapes that are the same.

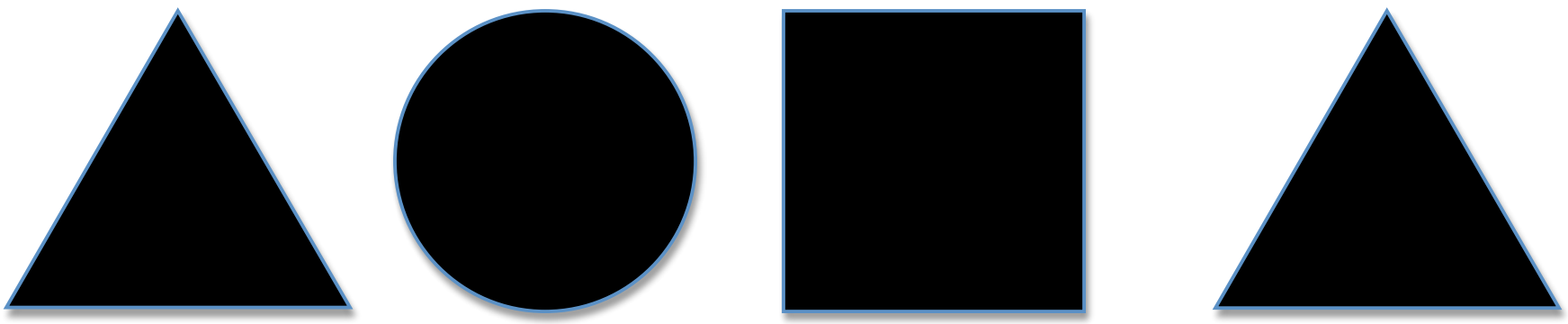

Color the animal that does not belong.

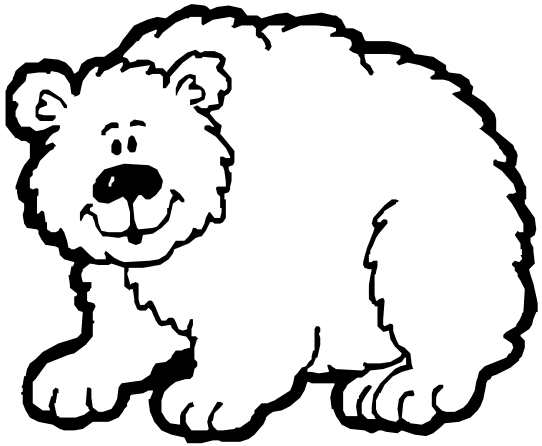

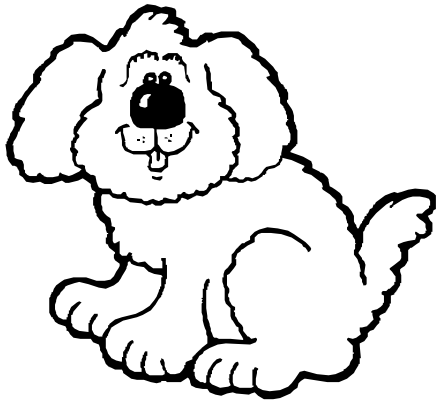

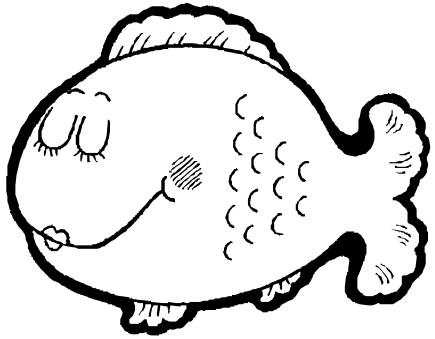

Color the objects that have the same shape.

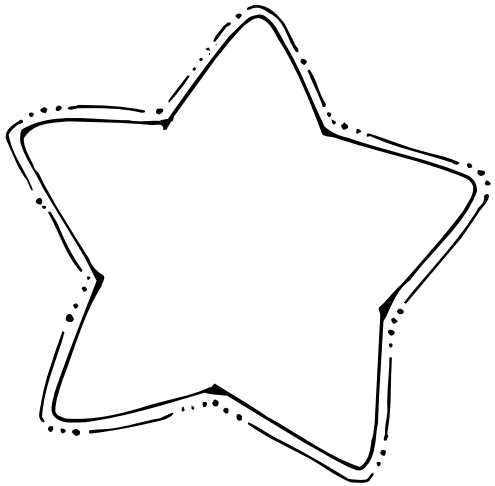

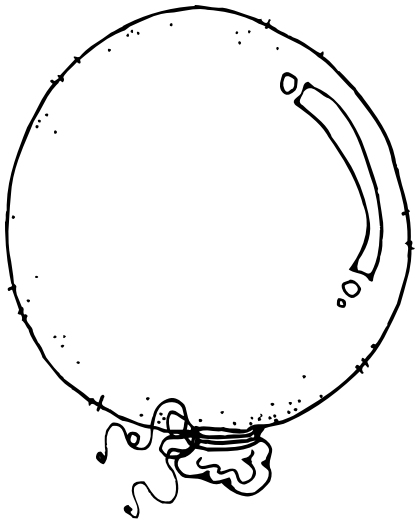

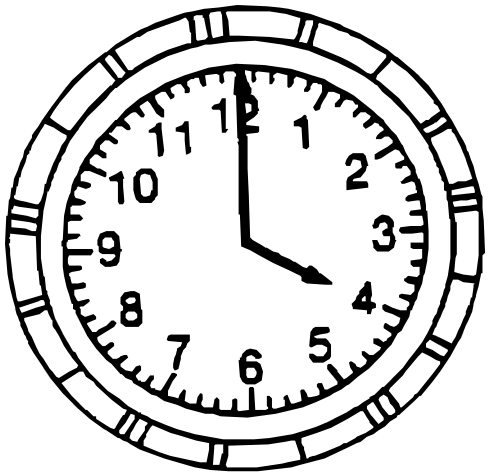

Circle the object that does not belong.

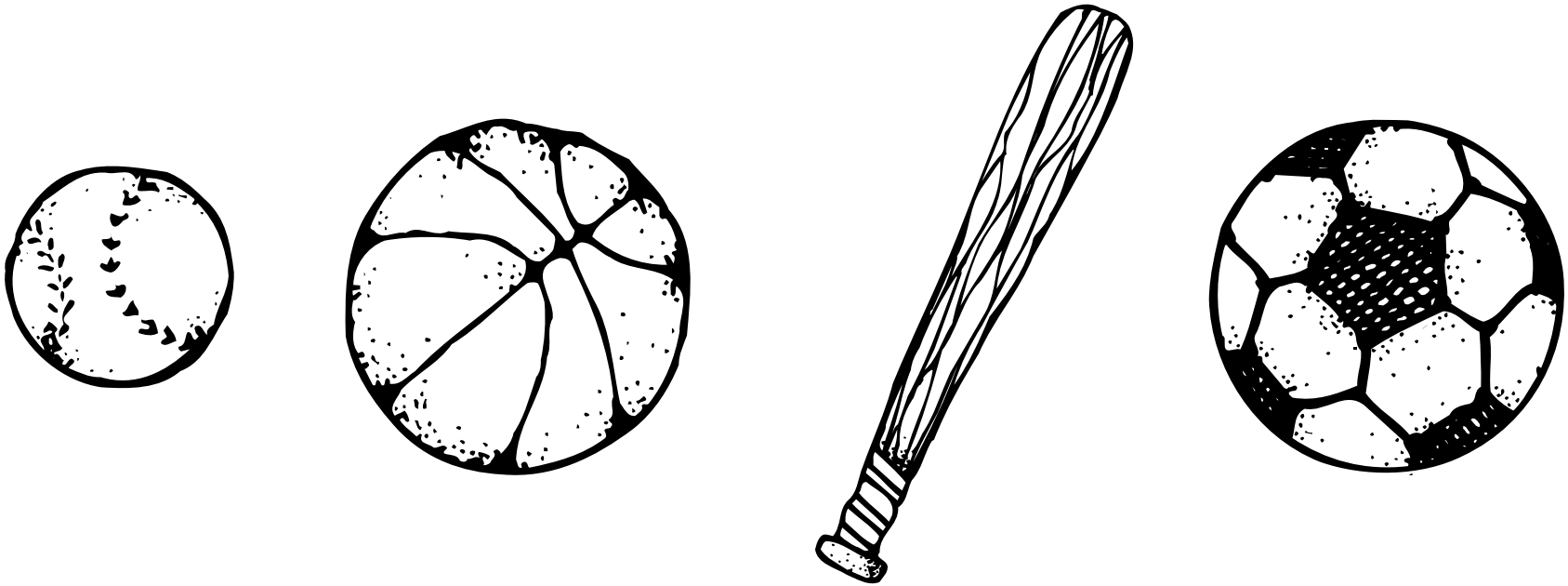

Draw a circle under the line.

Draw a circle on the line.

Draw a circle inside the square.

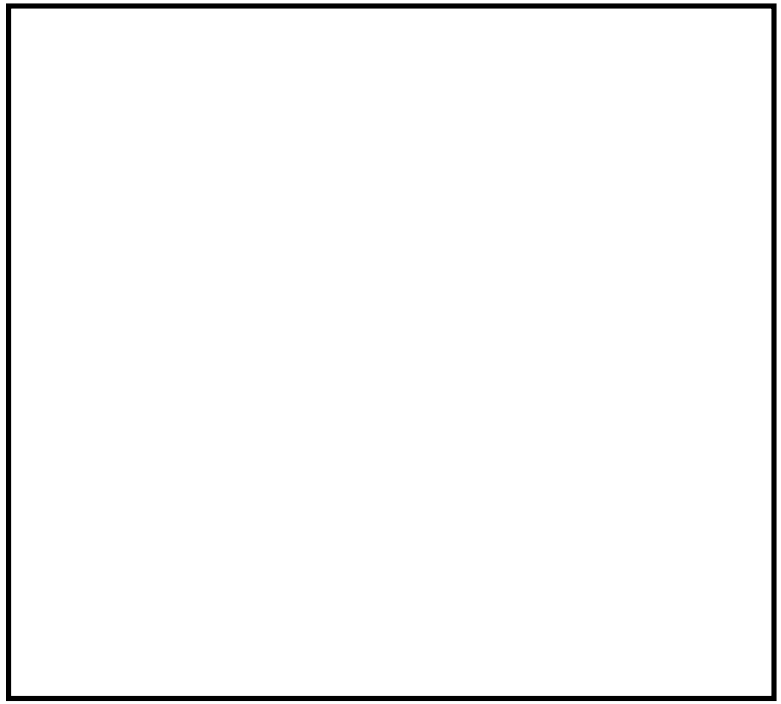

Draw a circle outside the square.

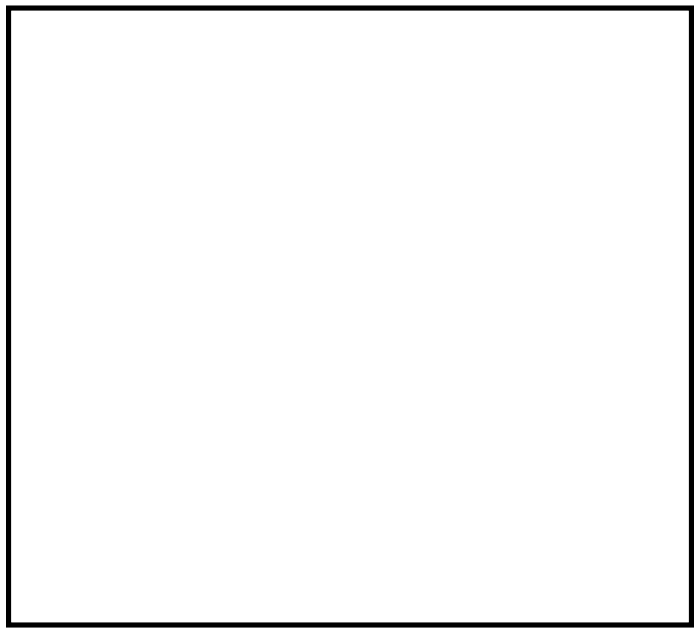

Color the top of the umbrella red, the middle blue, and the bottom black.

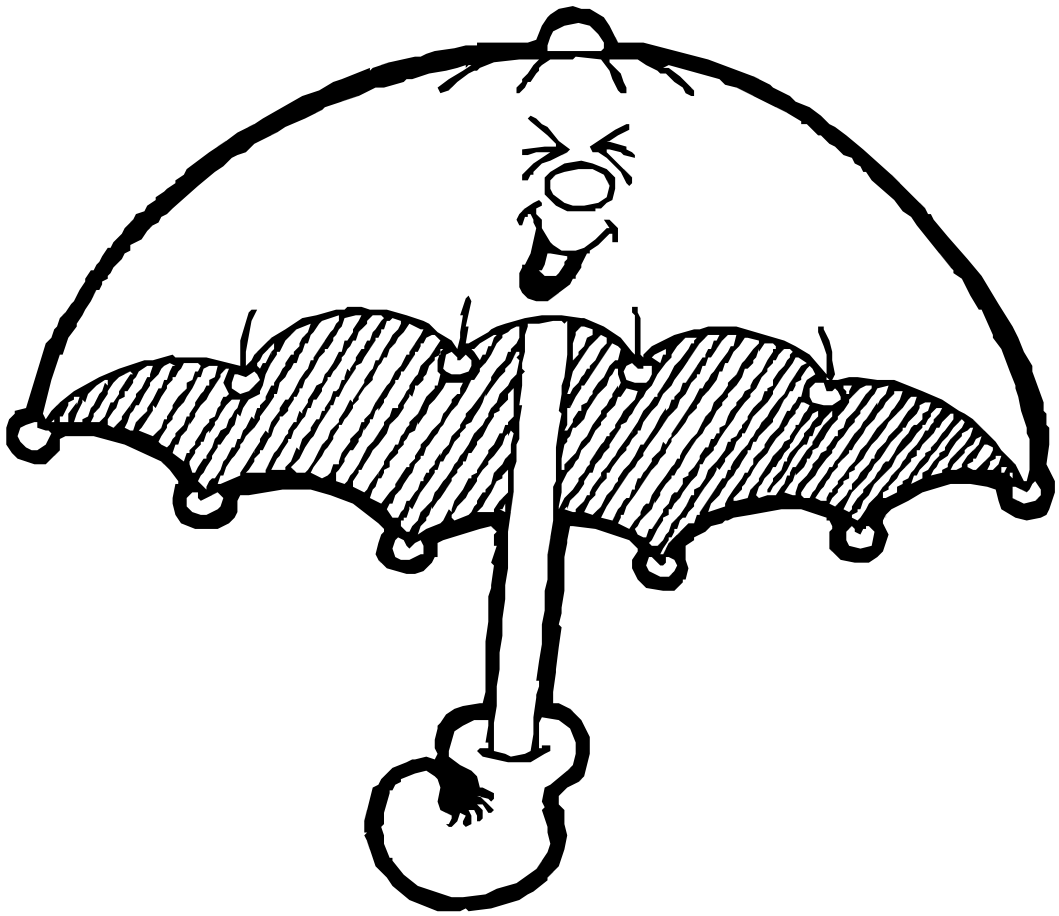

Color the top of the stoplight red, the middle yellow, and the bottom green.

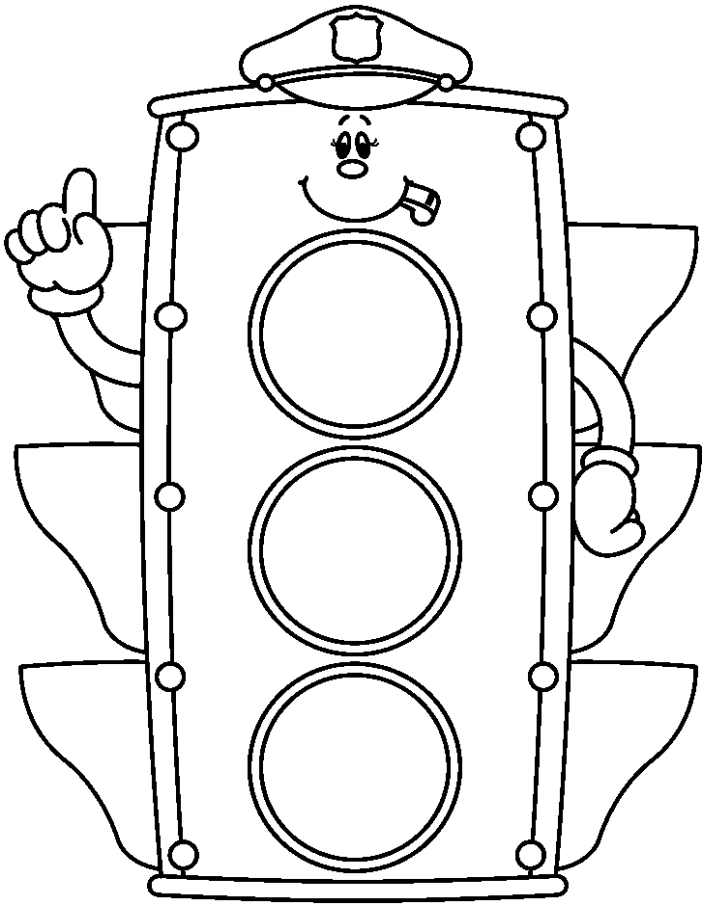

Color the animal before the cat brown.

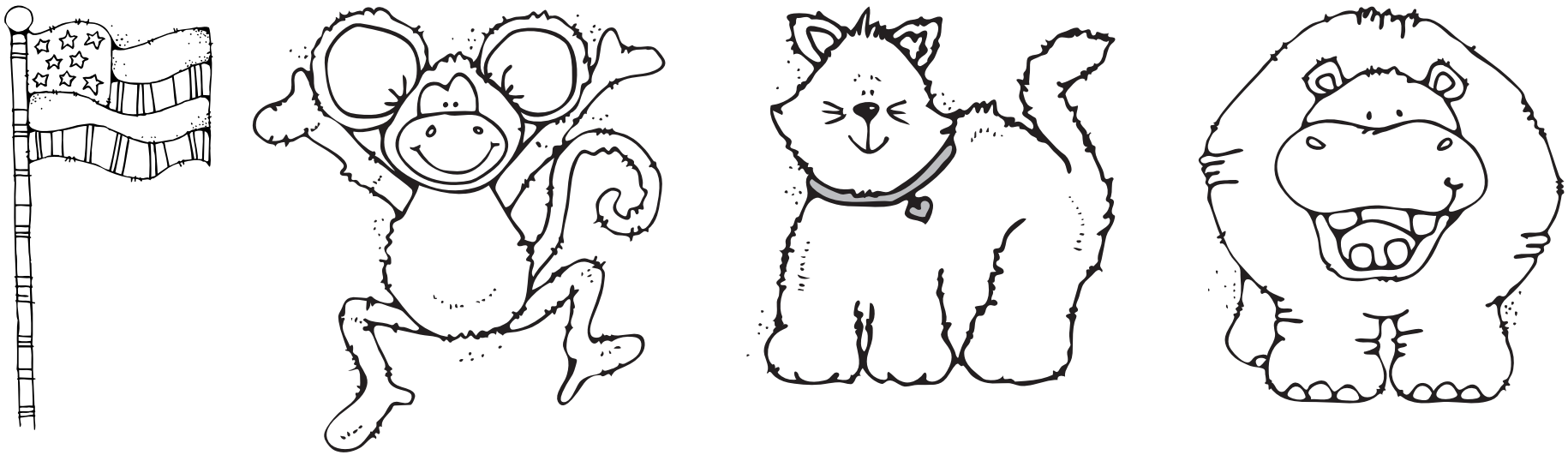

Color the animal after the cat purple.

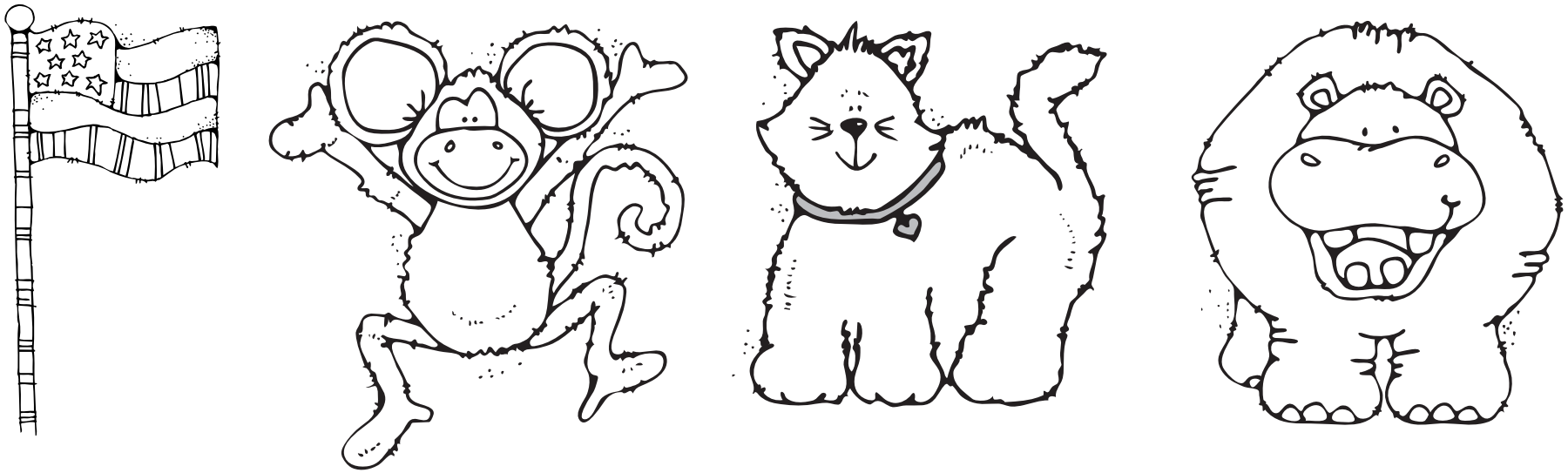

Color the apple on the right red and the apple on the left yellow.

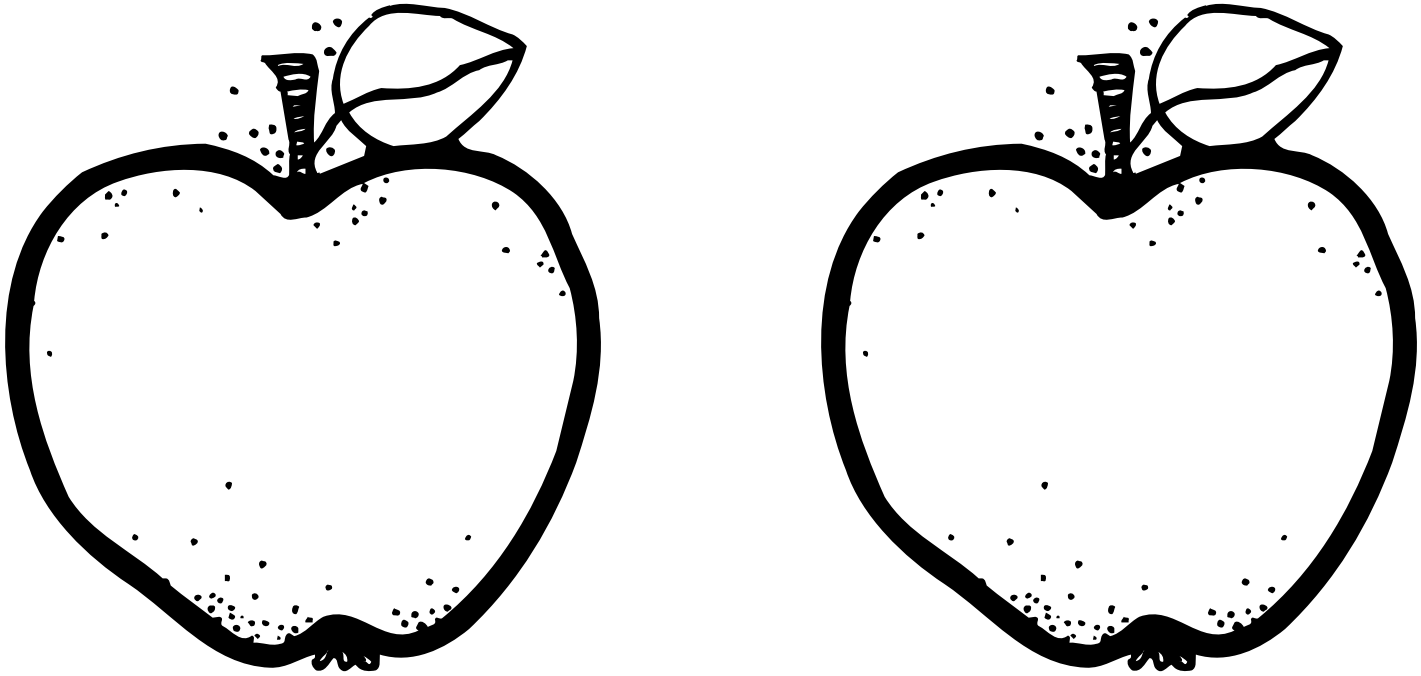

Color the leaf on the right green and the leaf on the left orange.

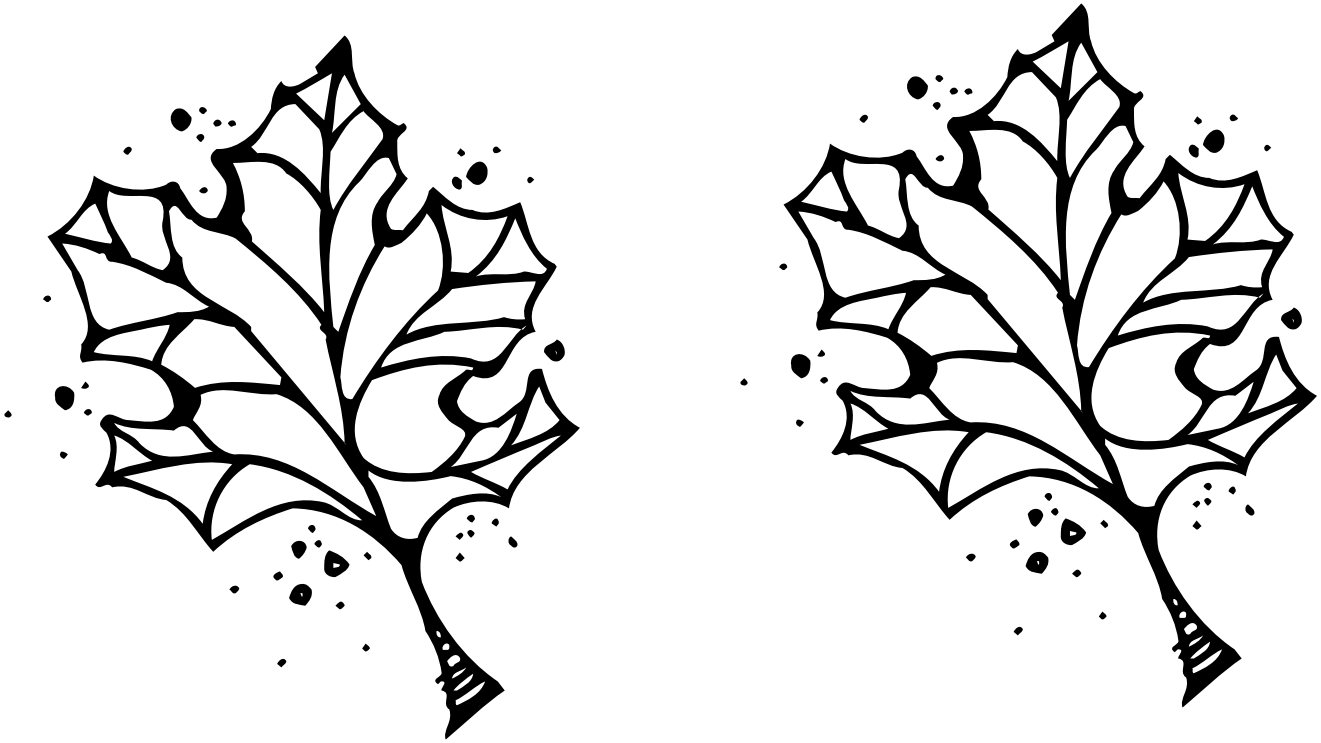

Circle the number that tells how many are in the group.

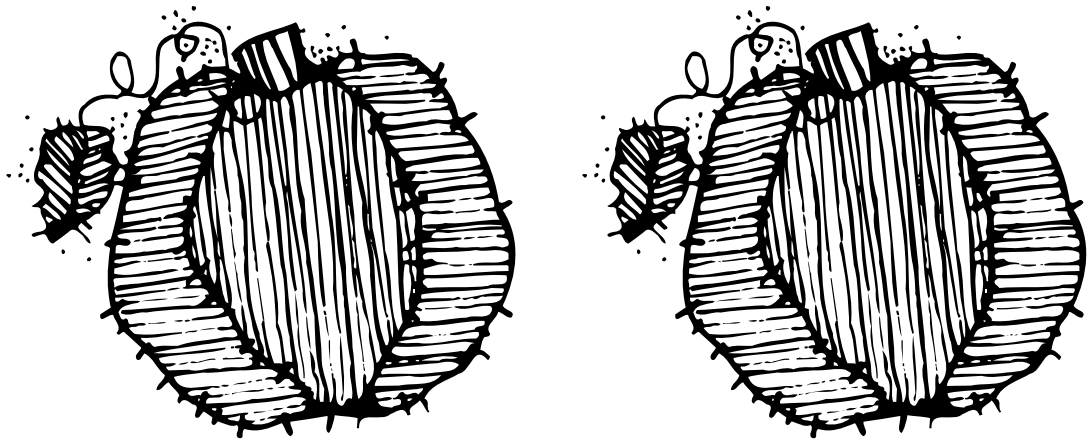

1 2 3

Show me a way to represent the number 3.

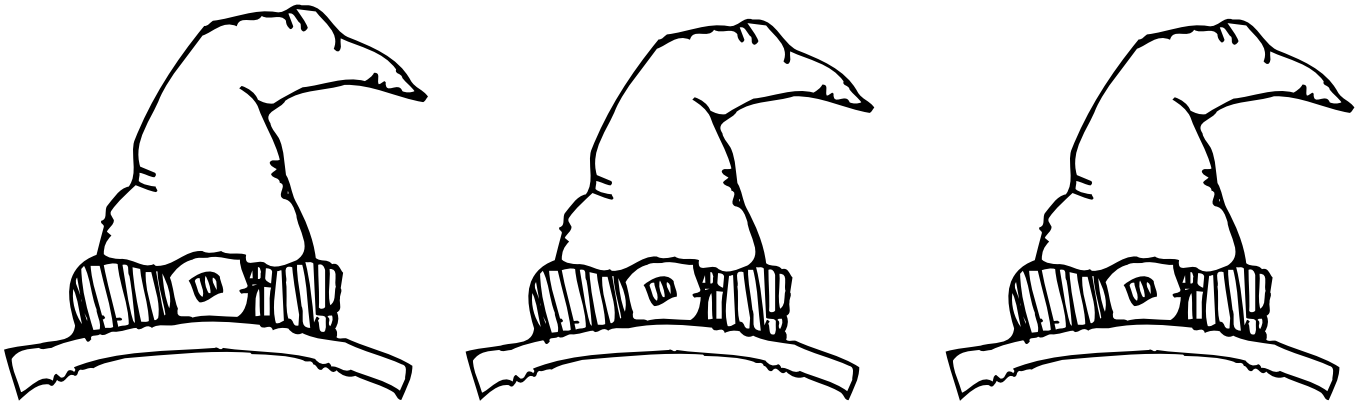

Count the number of hats and write the number.

_____

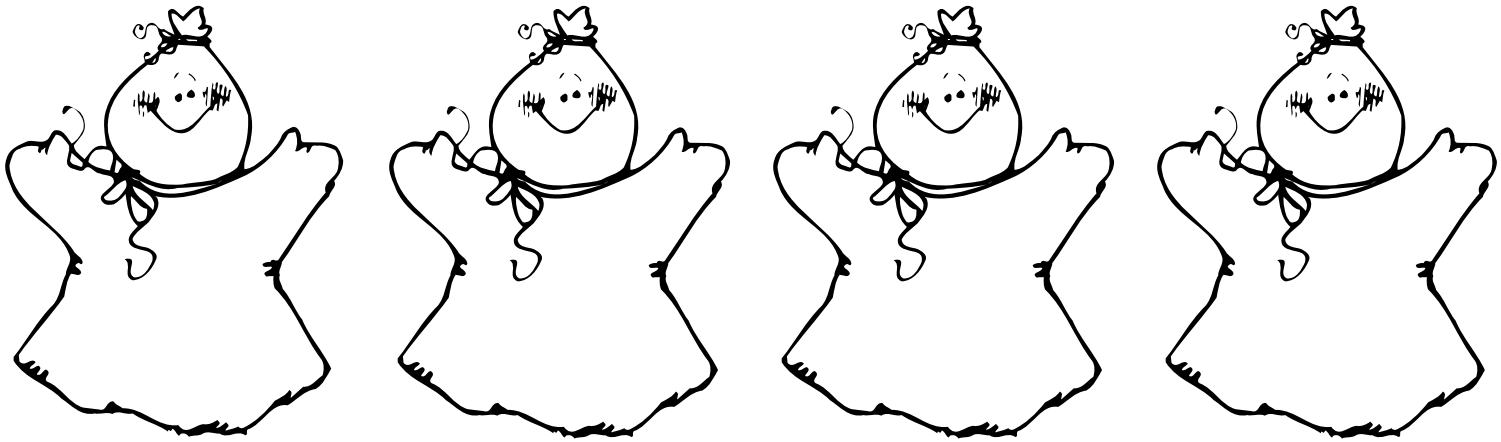

Circle the number that tells how many are in the group.

3 4 5

Show me a way to represent the number 5.

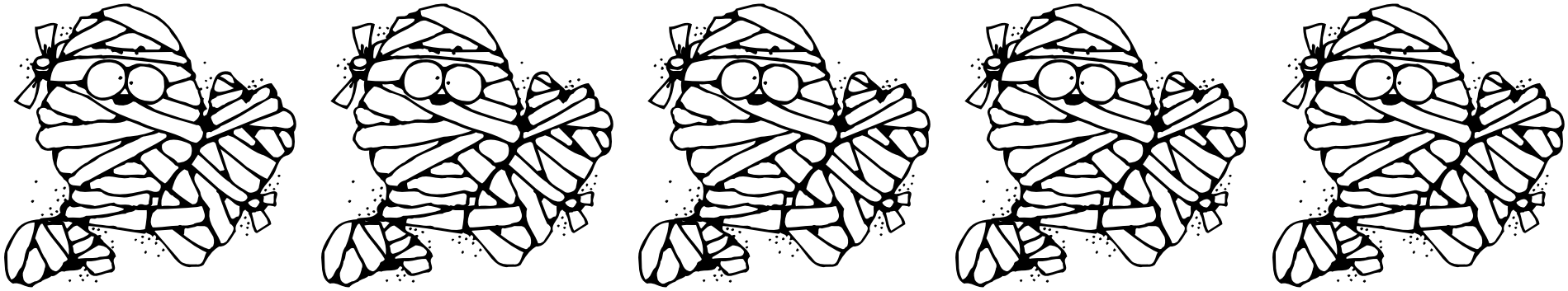

Count the number of objects and write the number.

_____

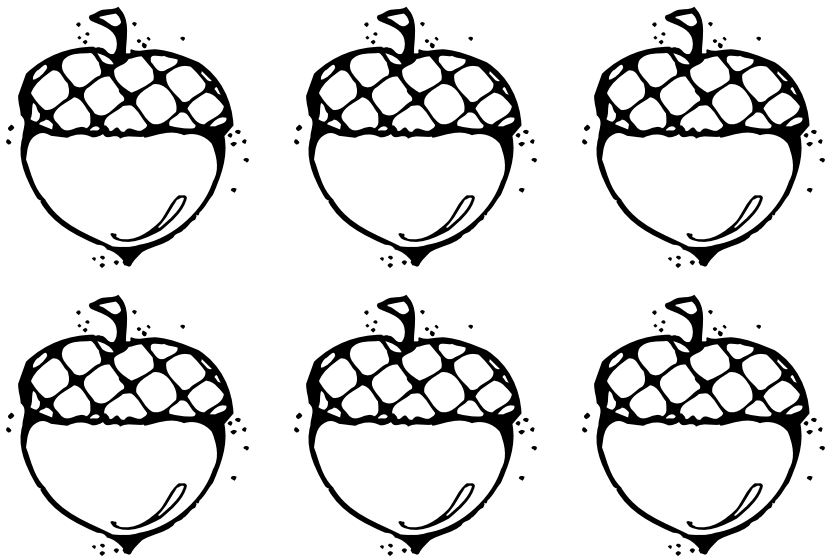

Circle the number that tells how many are in the group.

6 7 8

Show me a way to represent the number 7.

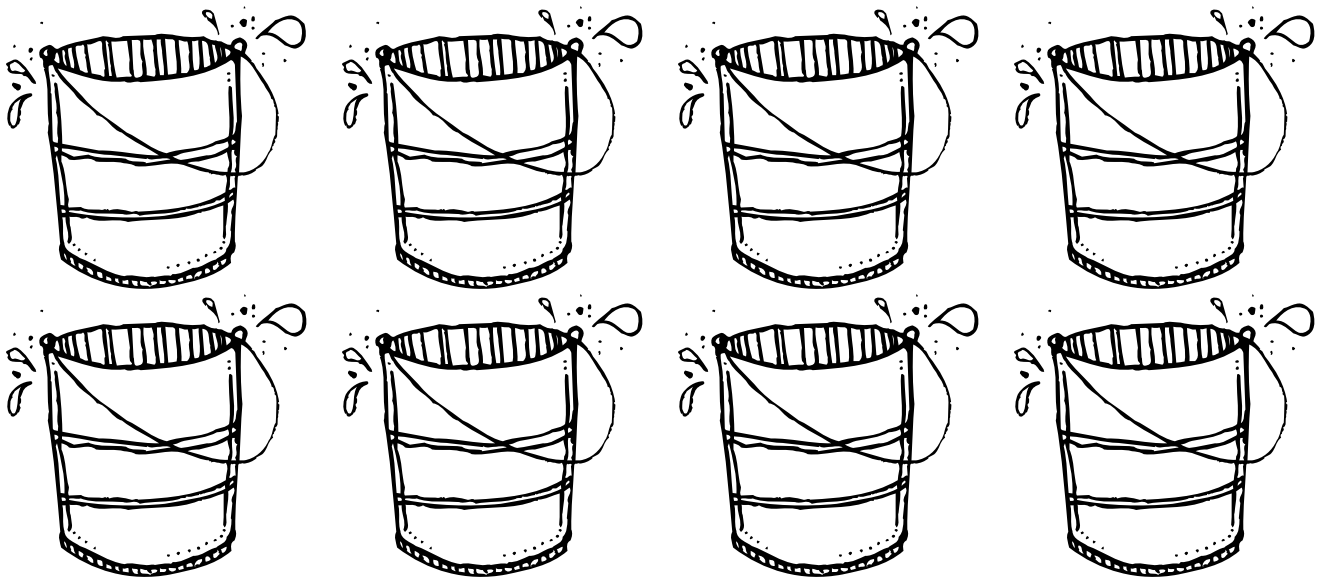

Count the number of objects and write the number.

_____

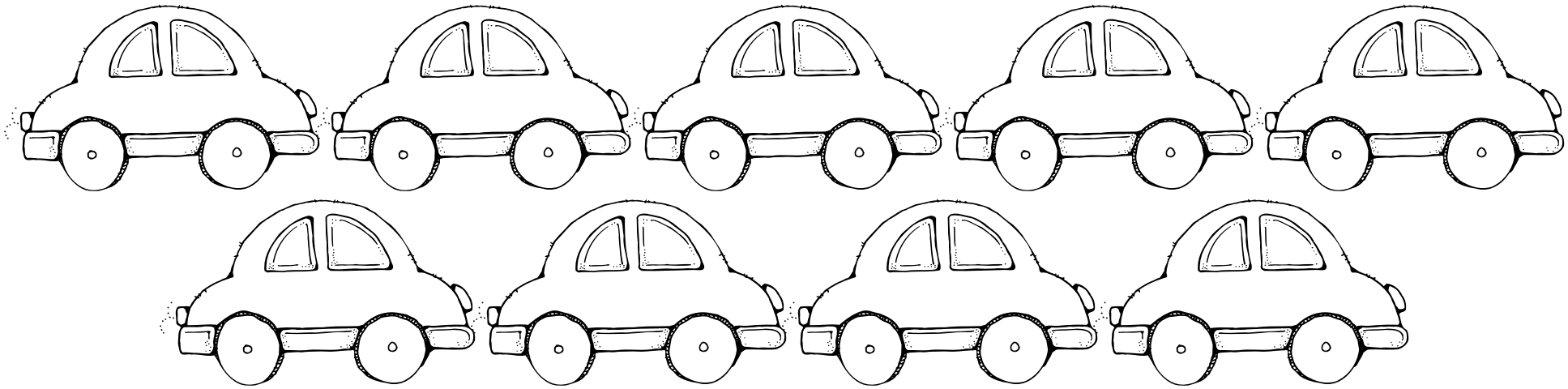

Circle the number of objects and write the number.

8 9 10

Show me a way to represent the number 10.

Represent the number 7 using a ten frame.

Represent the number 9 using a ten frame.

Fill in the missing numbers on the number line.

1 2 ___ 4 ___ 6 7 ___ ___ 10

Circle the number that is greater.

5 7

Color the group that has more.

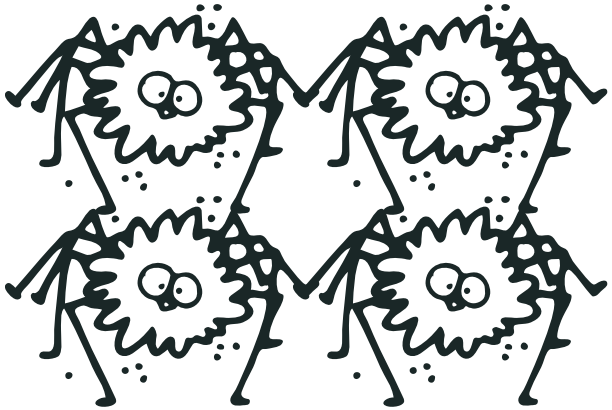

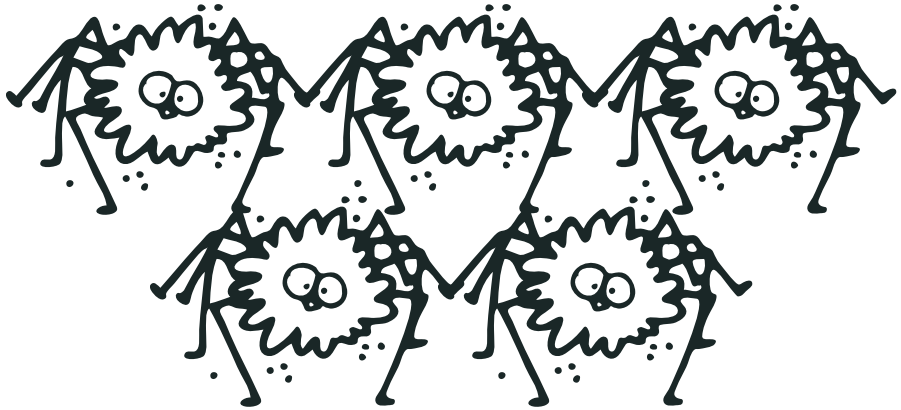

Color the group that has less.

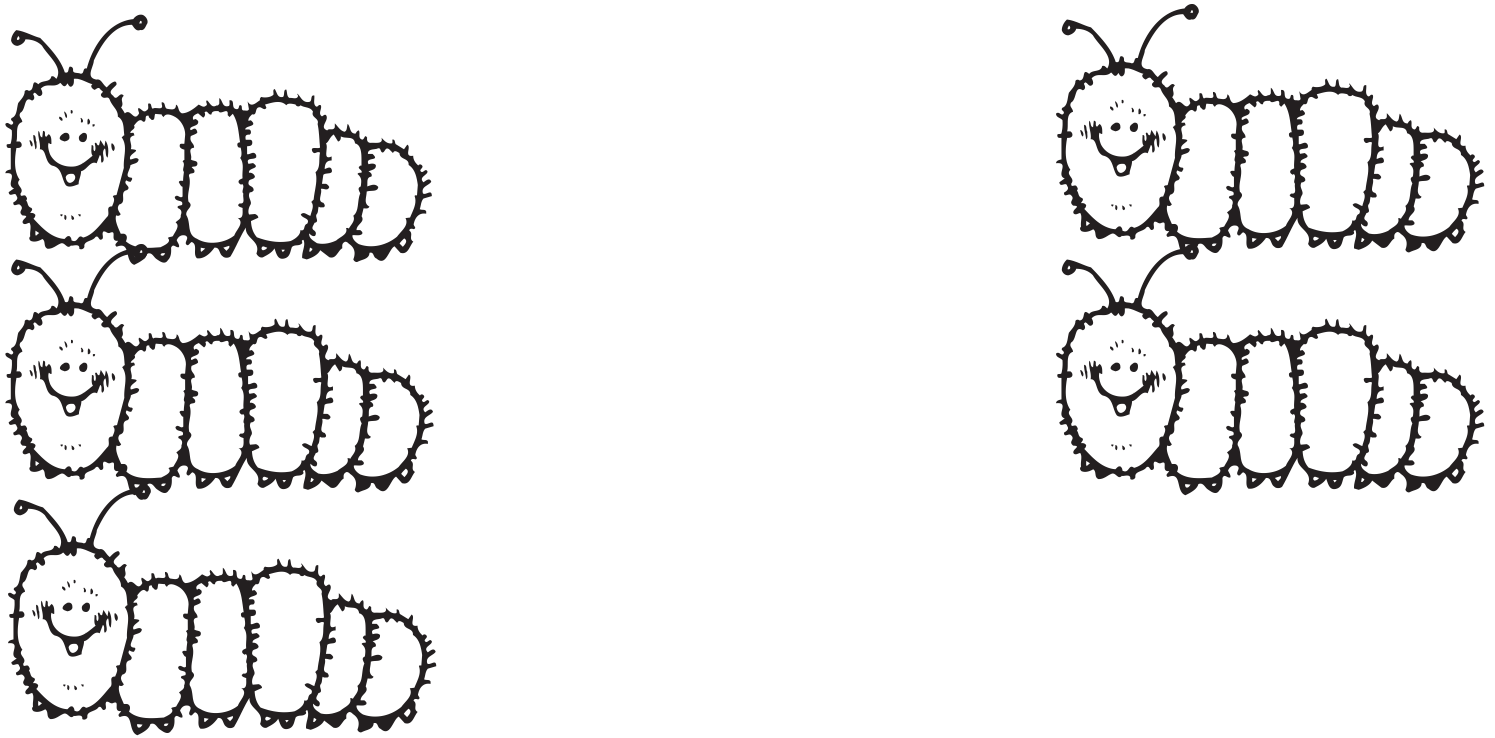

What is 1 more than 5? Write or draw an answer.

What is 1 less than 8? Write or draw an answer.

Draw a square.

Draw a triangle.

Draw a rectangle.

Color the object that is shaped like a sphere.

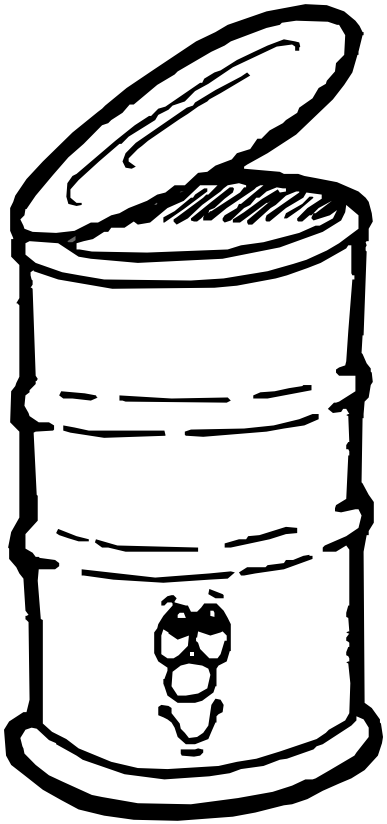

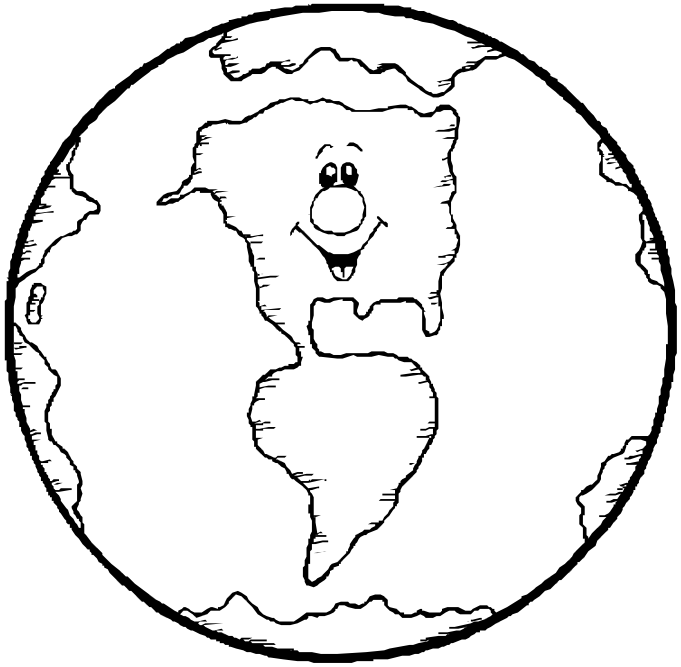

Color the object that is shaped like a cone.

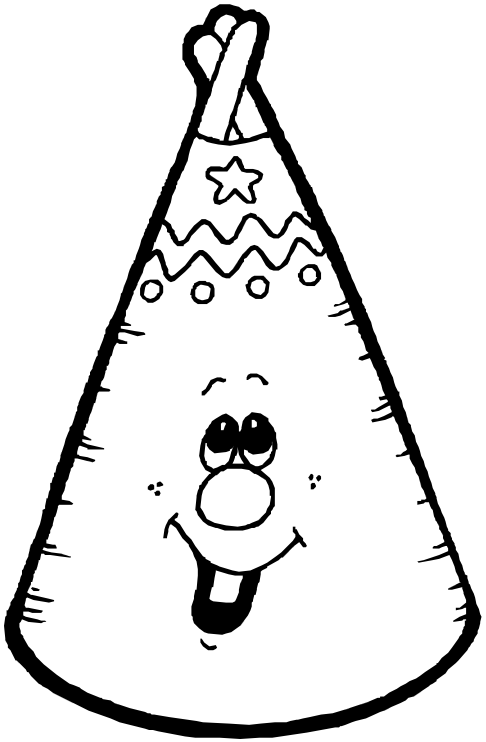

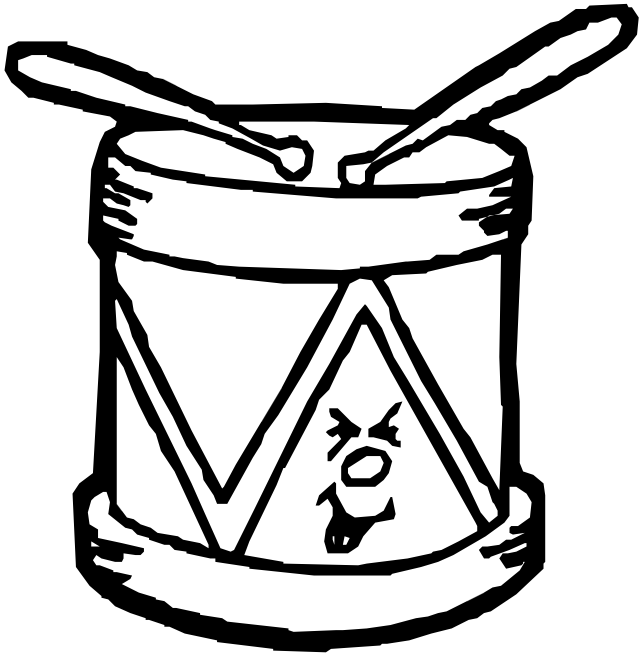

Color the object that is shaped like a cylinder.

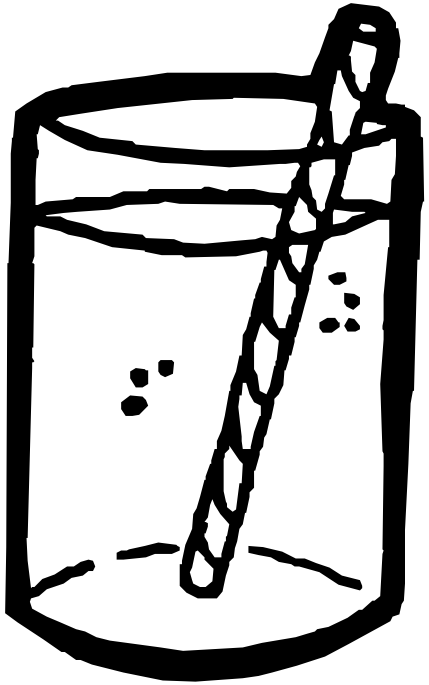

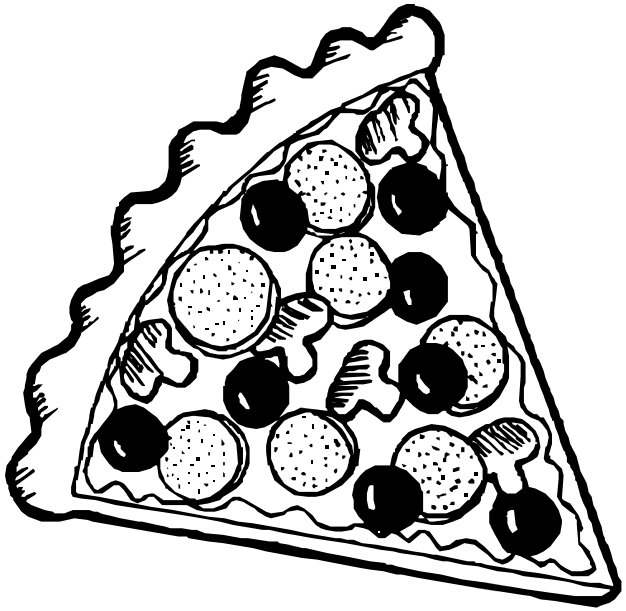

Color the object that is shaped liked a cube.

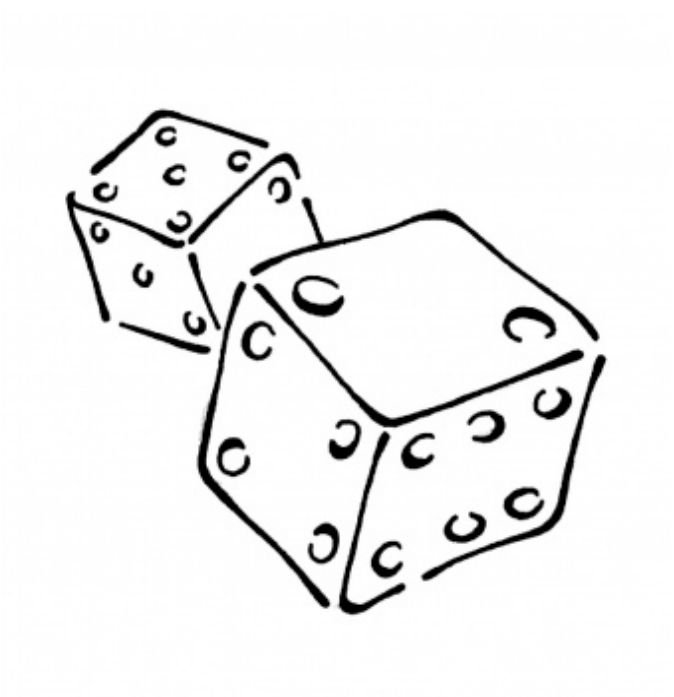

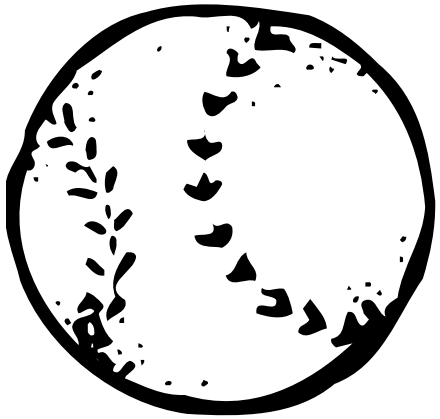

Draw 3 lines, a short one, a medium one, and a long one.

Measure the object with cubes.

Measure the object with cubes.

Circle the one that holds more.

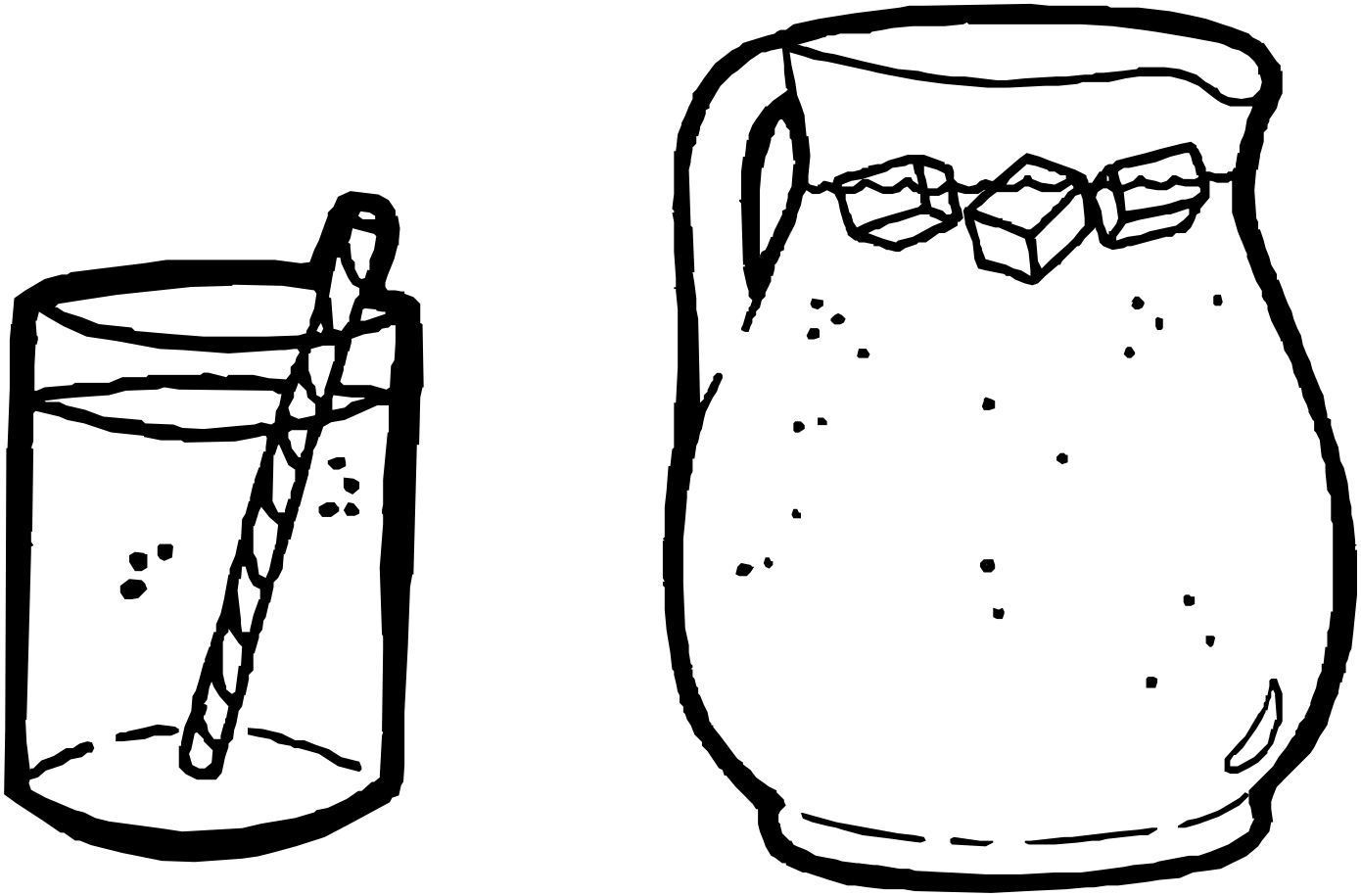

Color the object that is heaviest.

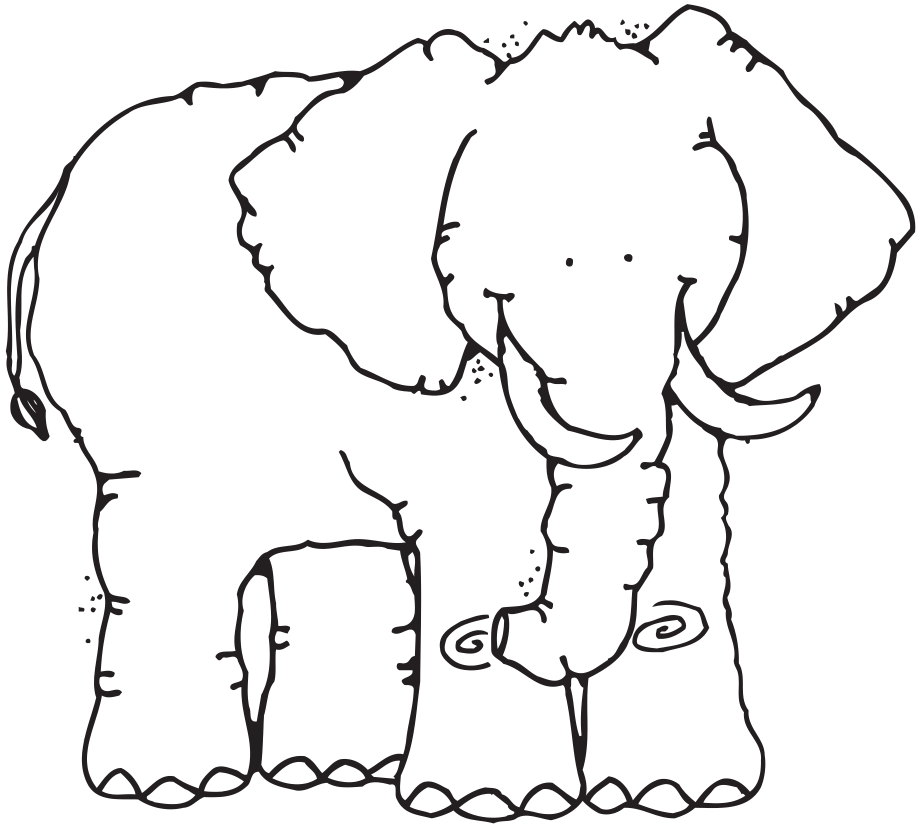

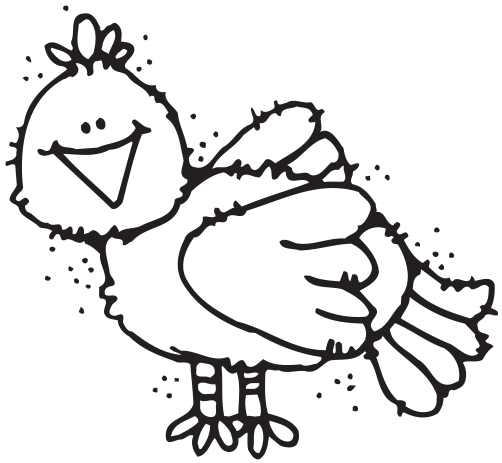

Color the object that is lightest.

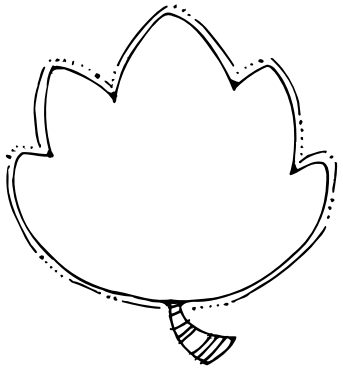

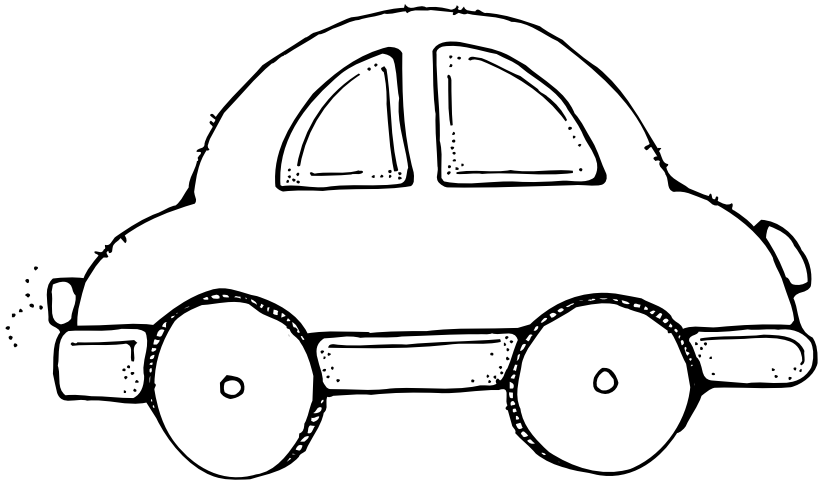

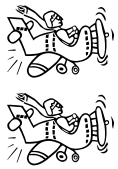

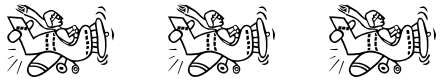

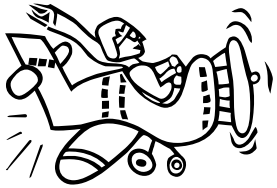

Write down how many are in each group. Draw a circle to join the groups. Add. Then read the sentence.

and

is

_____

Write down how many are in each group. Draw a circle to join the groups. Add. Then read the sentence.

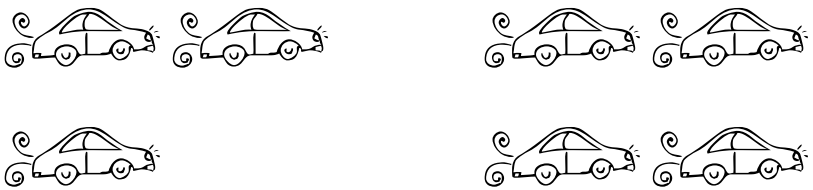

and is

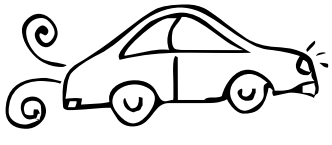

_____

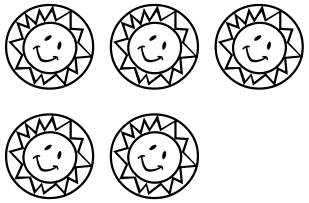

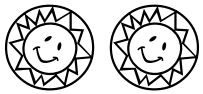

Write down how many are in each group. Draw a circle to join the groups. Add. Then read the sentence.

and is

_____

Listen to the story about the numbers. Draw pictures. Draw a circle to join the groups. Add. Then read the sentence.

2	and	1	is	

_____

Listen to the story about the numbers. Draw pictures. Draw a circle to join the groups. Add. Then read the sentence.

3 and 3 is ☐

_____

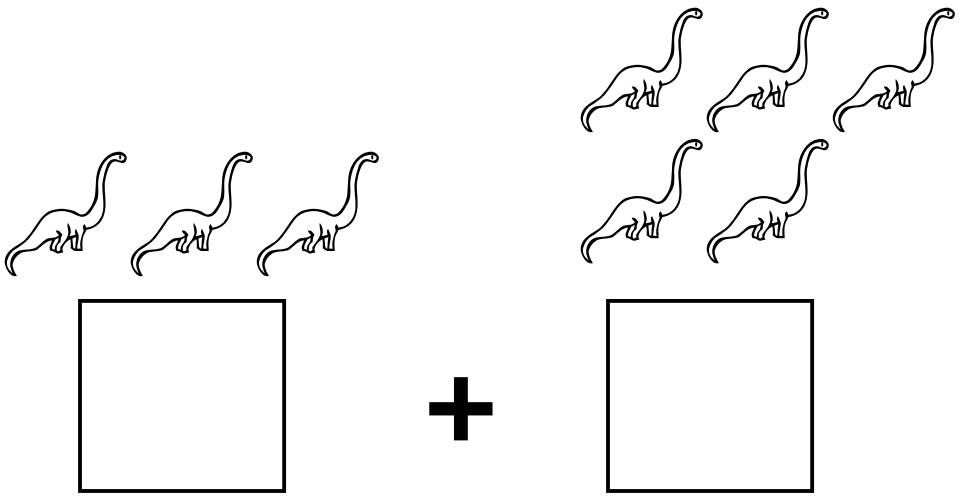

Write down how many are in each group.
Then read the number sentence.

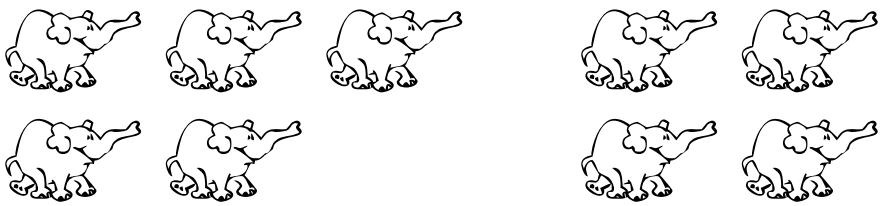

Write down how many are in each group. Draw a circle to join the groups. Add. Then read the addition sentence.

☐ + ☐ = ☐ 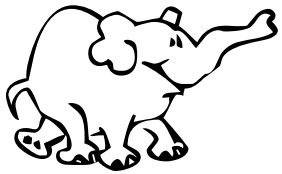 _____

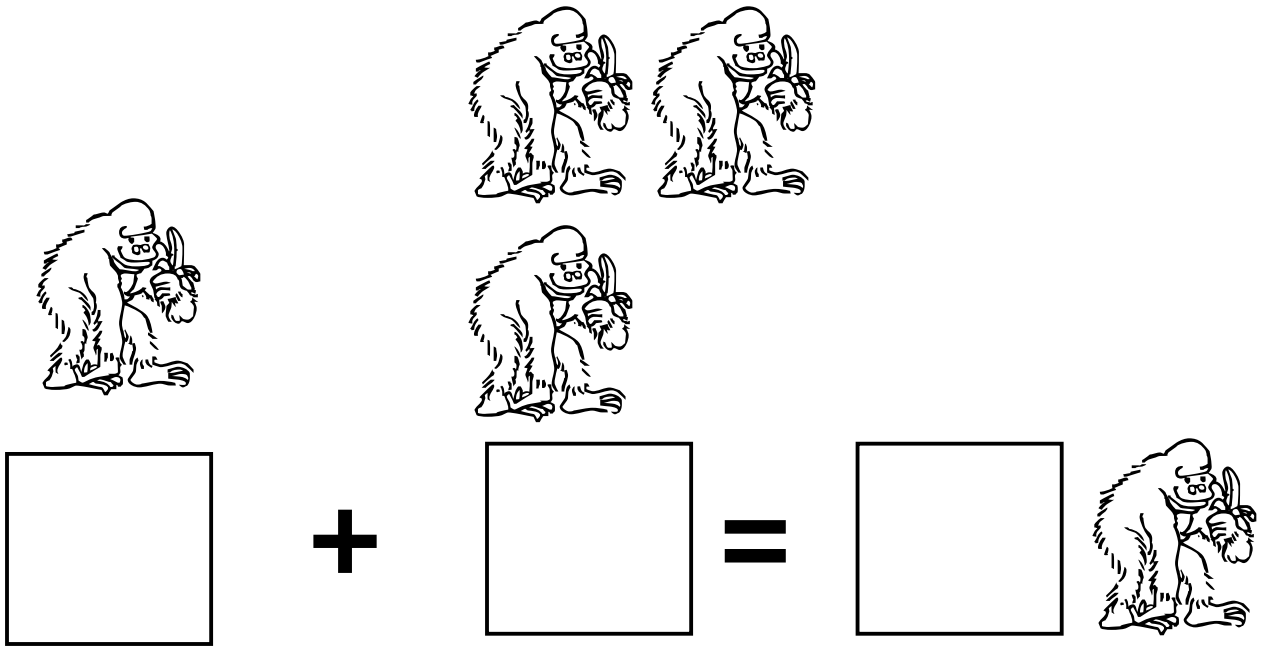

Write down how many are in each group. Draw a circle to join the groups. Add. Then read the addition sentence.

_____

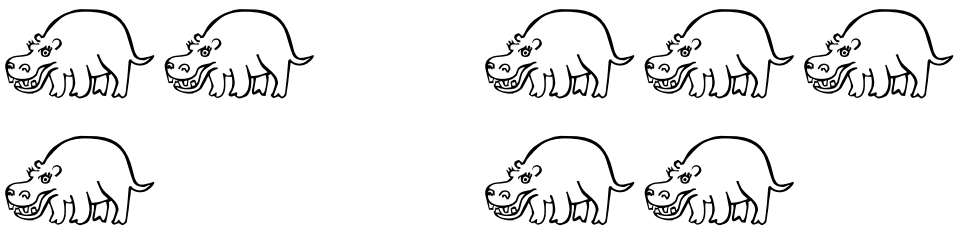

Write down how many are in each group. Draw a circle to join the groups. Add. Then read the addition sentence.

☐ + ☐ = ☐ 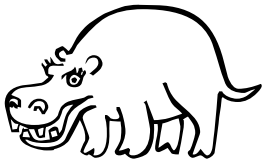 _____

Listen to the story about the numbers. Draw pictures. Draw a circle to join the groups. Add. Then read the addition sentence.

3 + 3 = ☐

_____

Listen to the story about the numbers. Draw pictures. Draw a circle to join the groups. Add. Then read the addition sentence.

0	+	4	=	

_____

Listen to the story about the numbers.

I have 3 apples. My mom gives me 1 more apple.
Now how many apples do I have?

Draw pictures. Draw a circle to join the groups. Add.

Now I have ___ apples!

Listen to the story about the numbers.

I have 6 balls. I got 2 new balls at the store. Now how many balls do I have?

Draw pictures. Draw a circle to join the groups. Add.

Now I have ___ balls!

Listen to the story.

There were 6 koalas in the tree. 2 koalas went to play on the ground. How many koalas are left in the tree?

Write down how many are left.

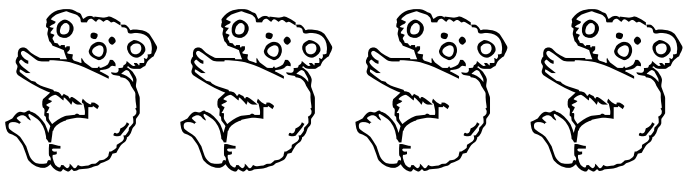

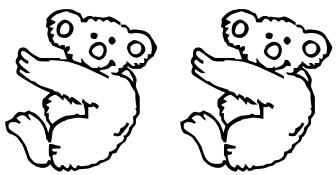

☐ are left.

Listen to the story.

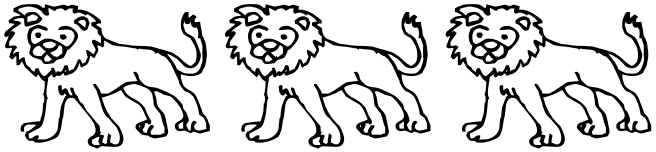

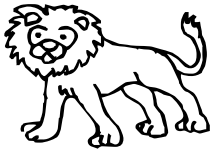

There are 4 lions in the shade. One lion goes out into the sunshine. How many lions are still in the shade.

Write down how many are left.

☐ are left.

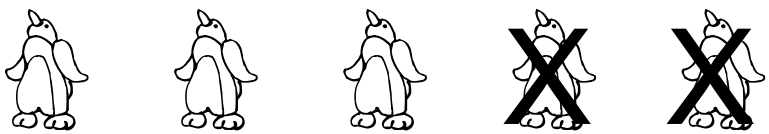

Listen to the story. Write down how many in all. Write how many go away. Subtract. Then read the subtraction sentence.

☐ take away ☐ is ☐ 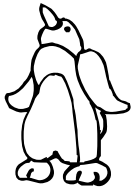 _____

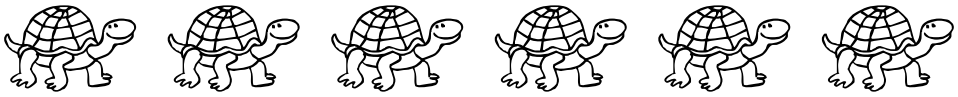

Listen to the story. Write down how many in all. Cross out how many leave. Write how many leave. Subtract. Then read the subtraction sentence.

□ - □ = □ 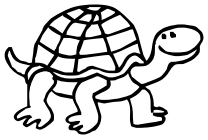 _____

Comparing.

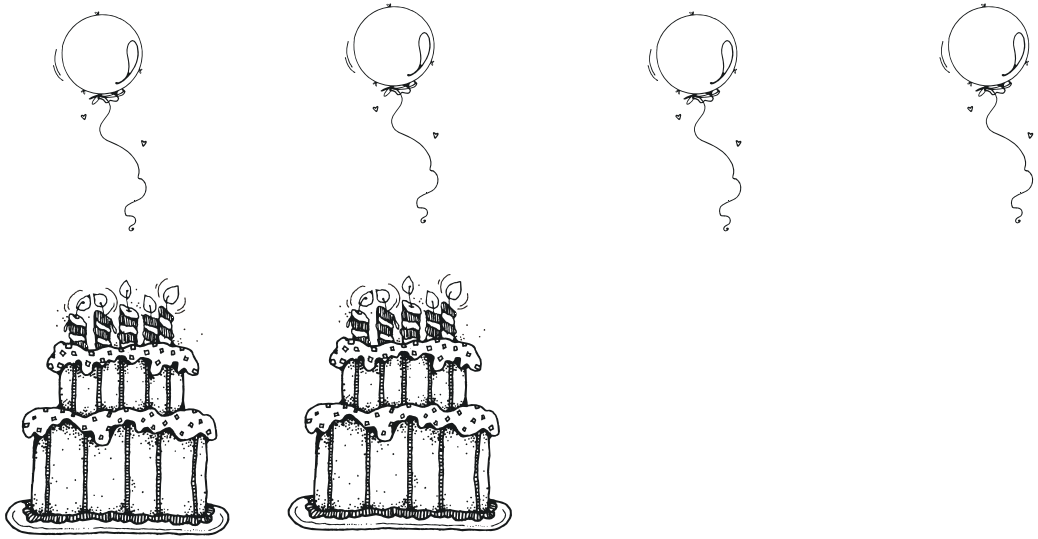

There are 4 balloons and 2 cakes.
Are there more balloons or more cakes? How many more?

☐ more 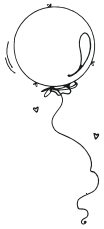 .

Comparing.

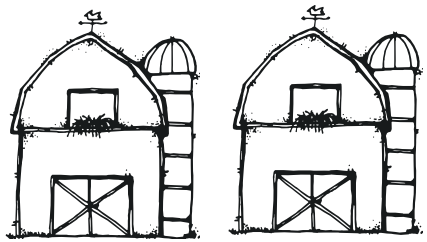

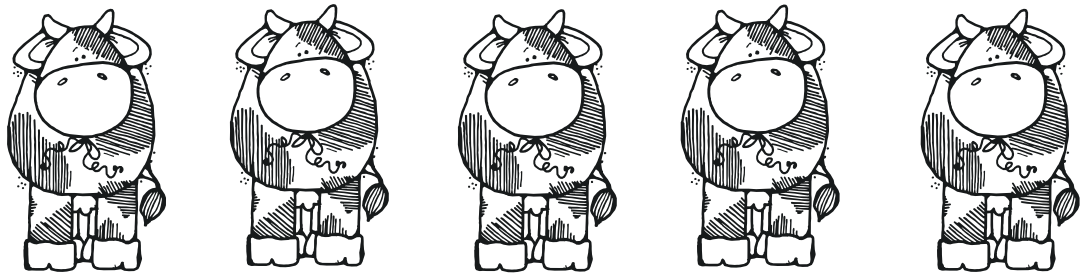

There are 2 barns and 5 cows.
Are there more barns or more cows? How many more?

☐ more 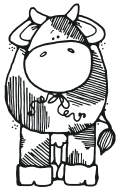 .

Comparing.

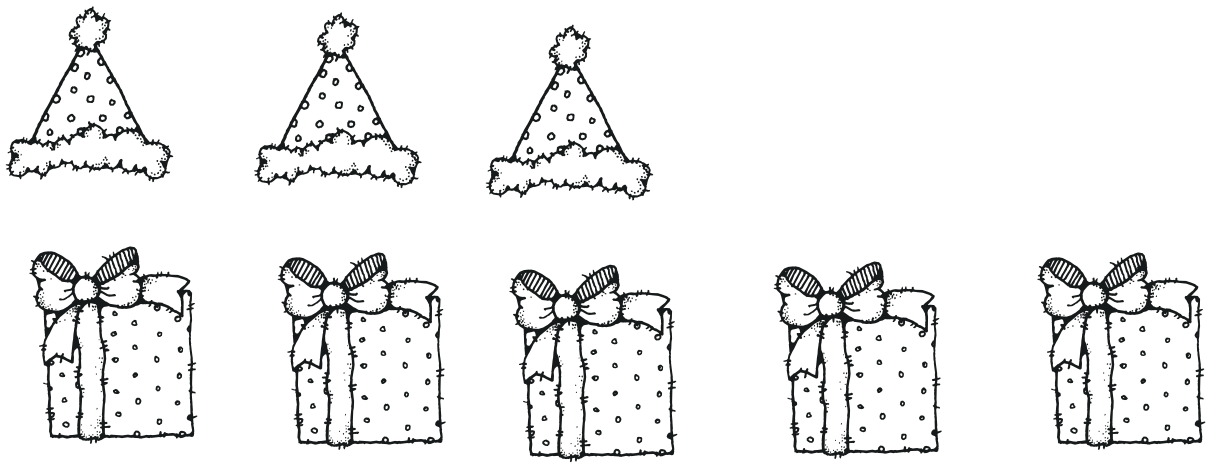

There are 3 party hats and 5 presents.
Are there fewer hats or fewer presents? How many fewer?

☐ fewer 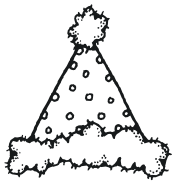 .

Comparing.

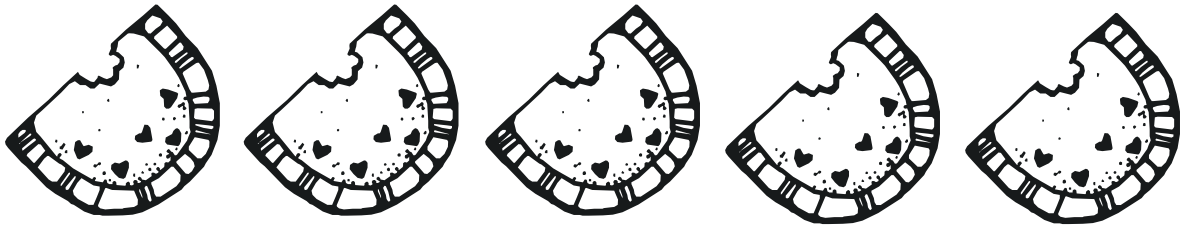

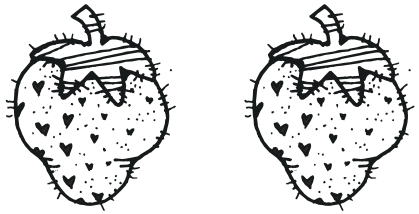

There are 5 slices of watermelon and 2 strawberries.
Are there fewer slices of watermelon or fewer strawberries?
How many fewer?

☐ fewer 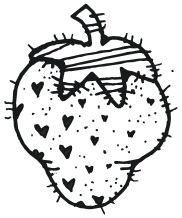 .

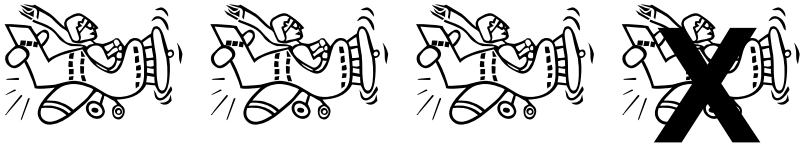

Listen to the story. Write down how many in all. Write how many leave.

☐ - ☐

Listen to the story. Write down how many in all. Cross out how many leave. Write how many leave. Subtract. Read the subtraction sentence.

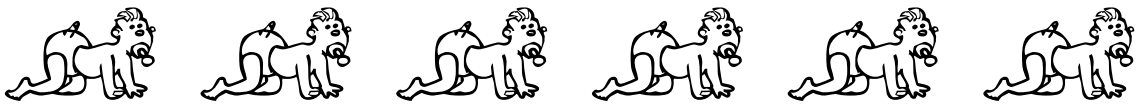

□ - □ = □ 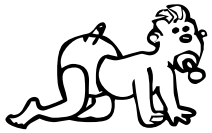 _____

Listen to the story. Write down how many in all. Cross out how many leave. Write how many leave. Subtract. Read the subtraction sentence.

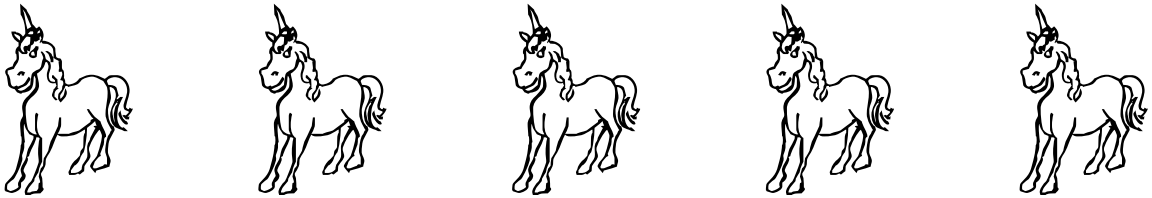

☐ - ☐ = ☐ 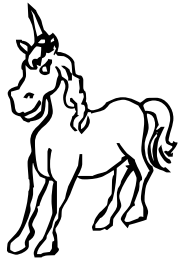 _____

Listen to the story about the numbers.

I had 6 skittles. I gave 2 skittles to my sister.
Now how many skittles do I have?

Draw pictures. Cross out the skittles that are taken away. Subtract.

Now I have ___ skittles!

Listen to the story about the numbers.

I got 8 books from the library. I had to take 3 of them back to the library. Now how many books do I have?

Draw pictures. Cross out the books that are taken away. Subtract.

Now I have ___ books!

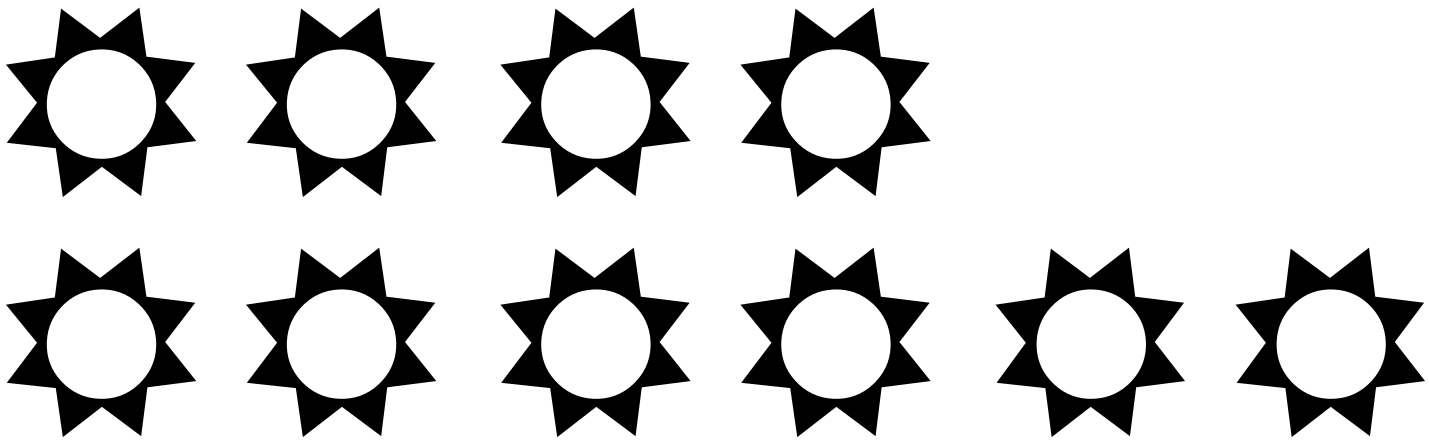

Circle the number that tells how many are in the group.

10 11 12

Show me a way to represent the number 11.

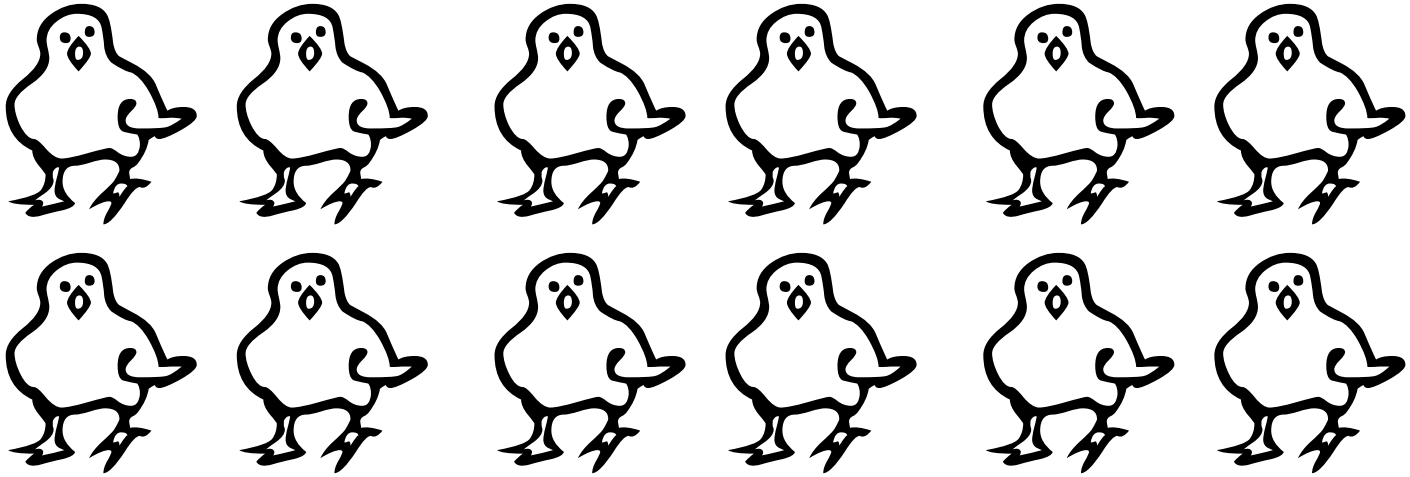

Count the number of objects and write the number.

_____

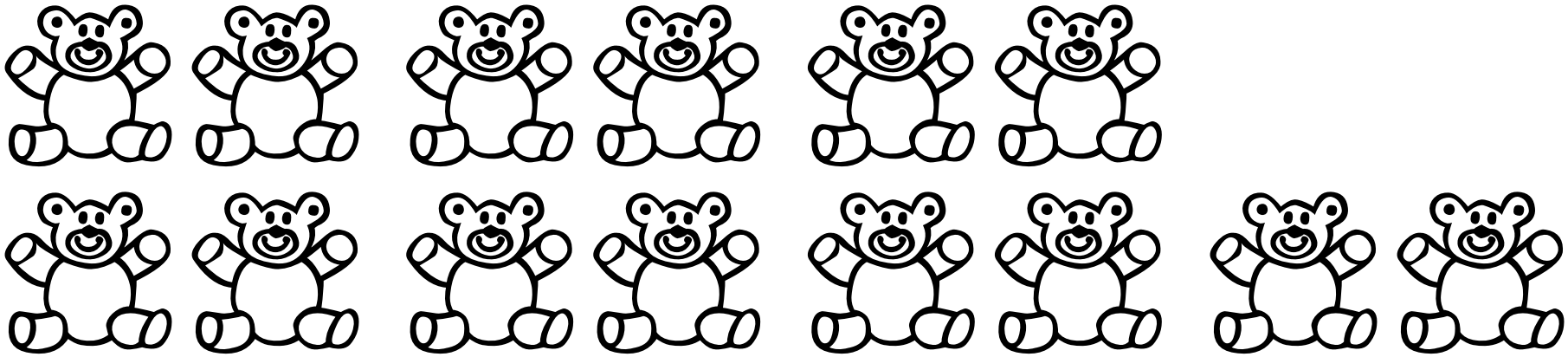

Circle the number that tells how many are in the group.

12 13 14

Represent the number 13 using ten frames.

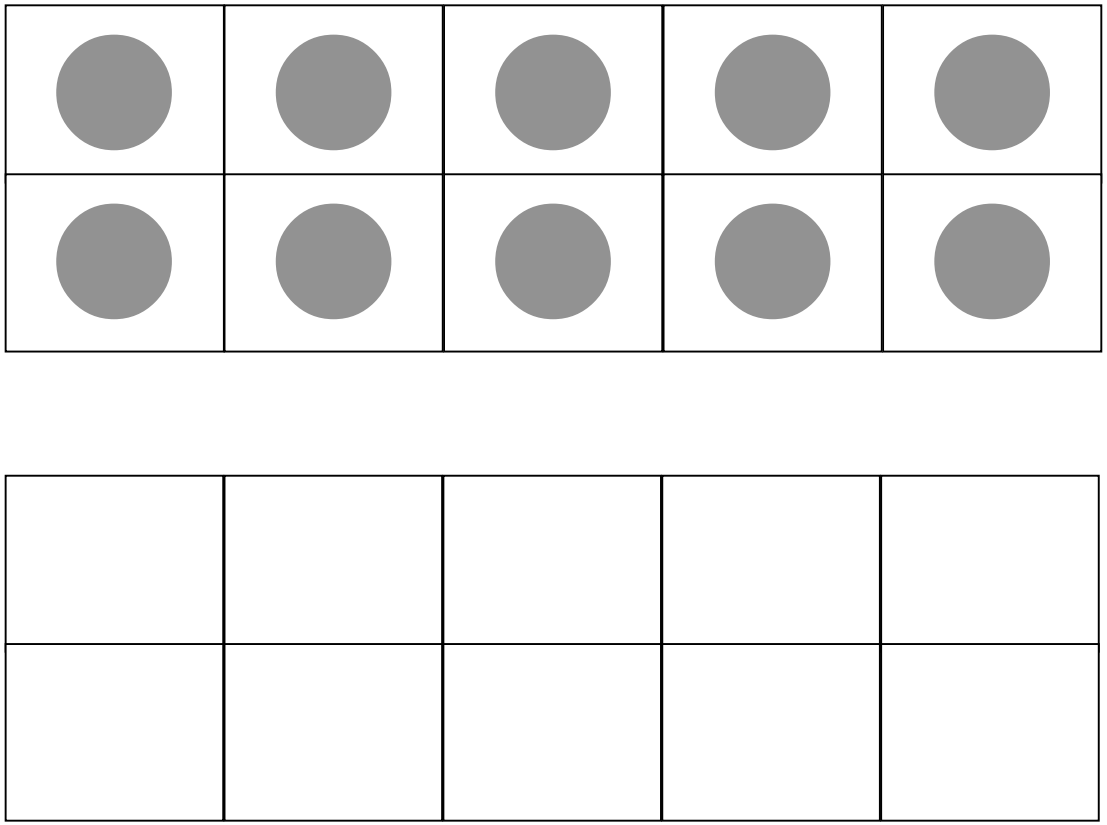

Count the number of objects and write the number.

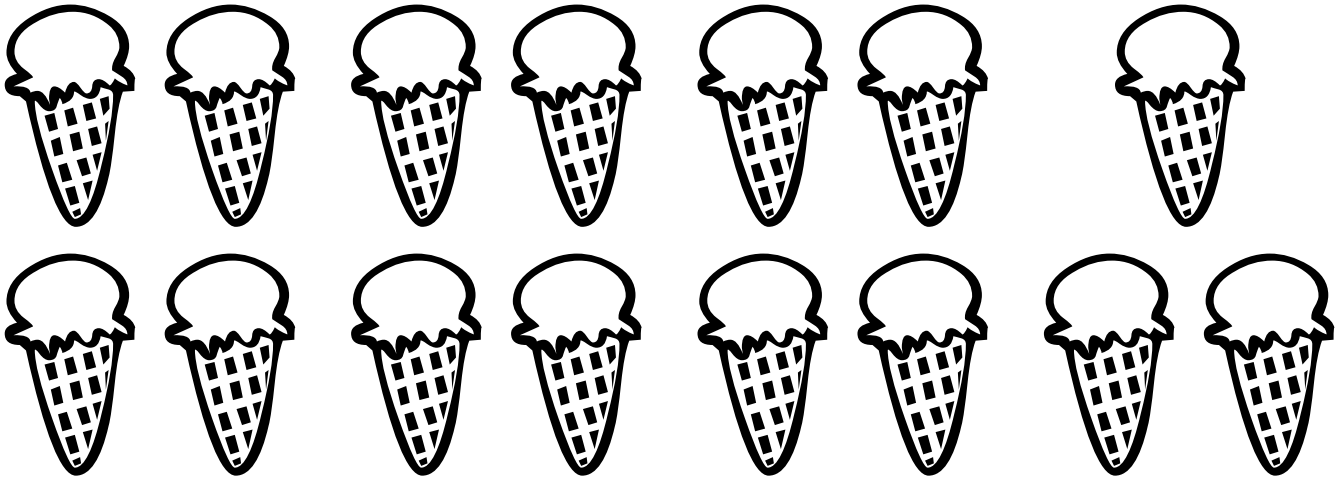

_____

Show me a way to represent the number 14.

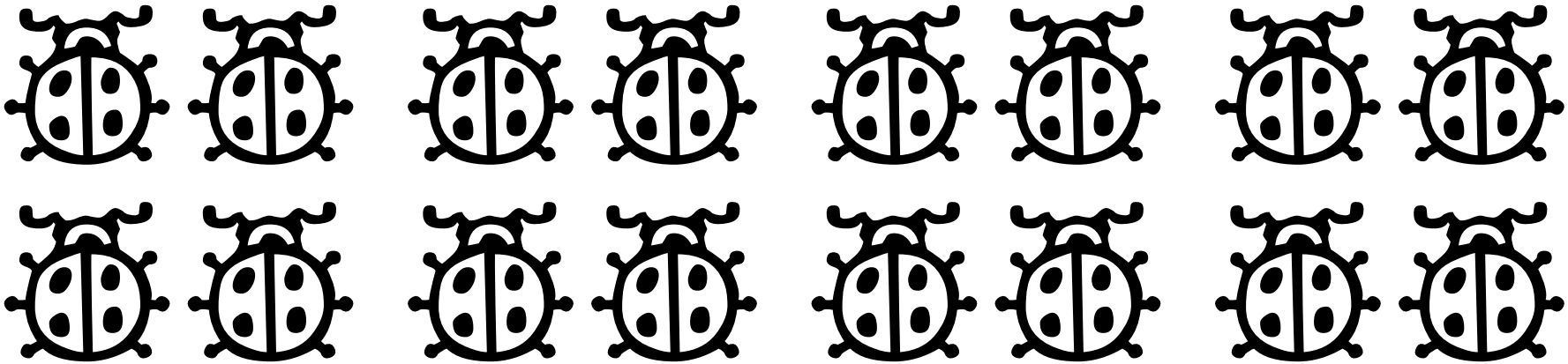

Circle the number that tells how many are in the group.

14 15 16

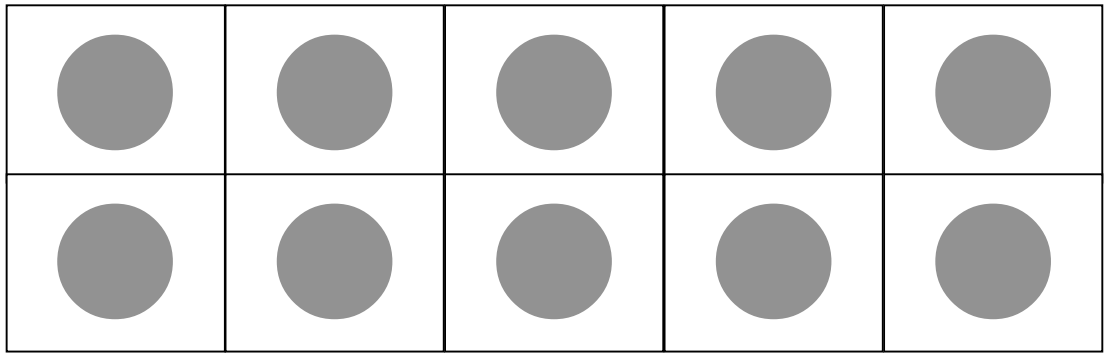

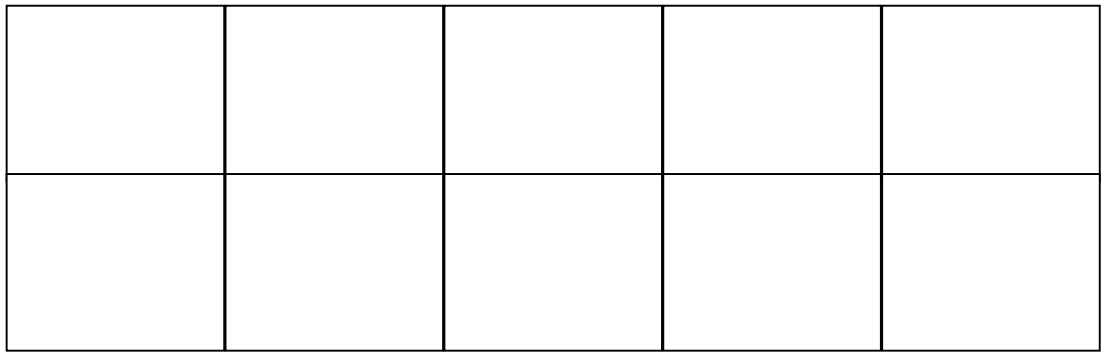

Represent the number 15 using ten frames.

Show me a way to represent the number 17.

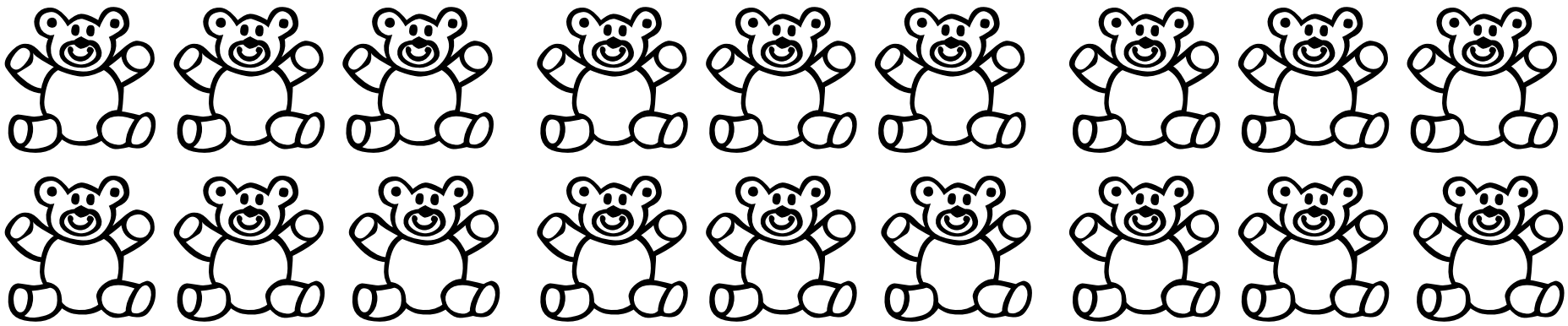

Count the number of objects and write the number.

_____

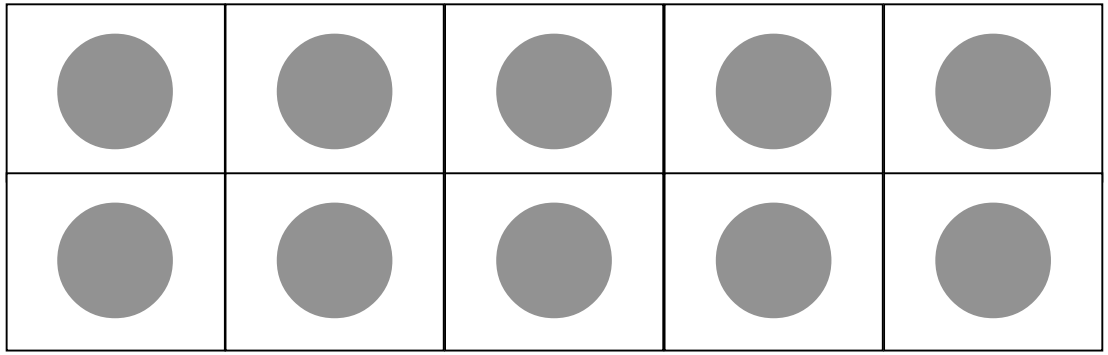

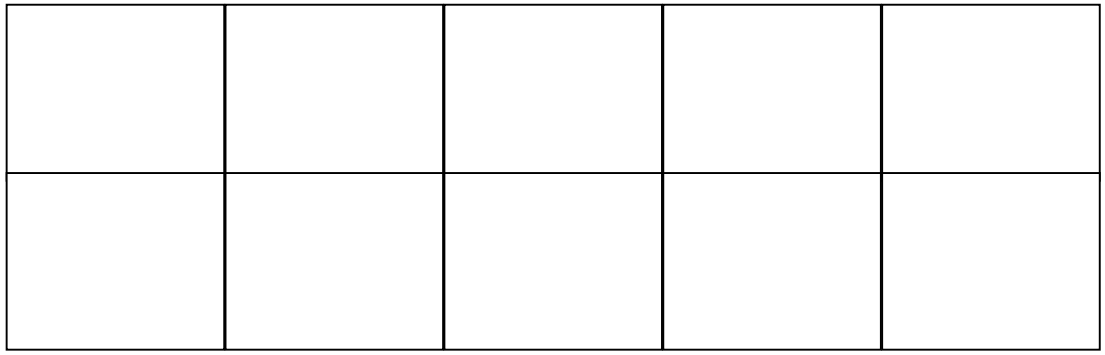

Represent the number 20 using ten frames.

Counting groups of ten.

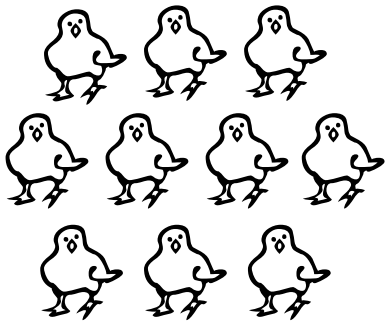

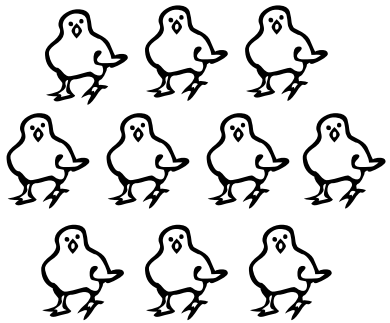

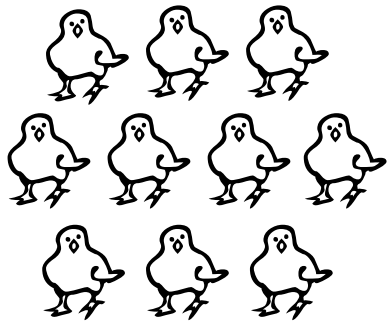

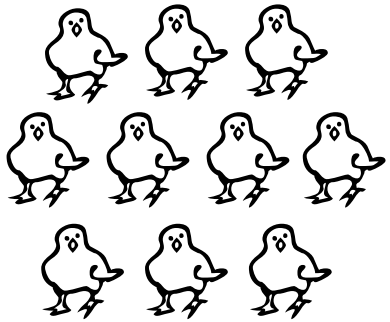

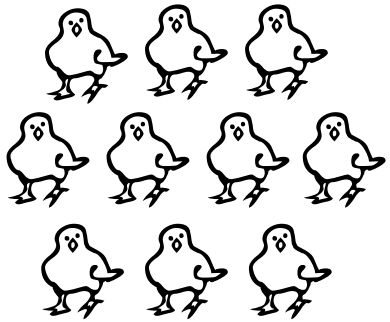

30 40 50

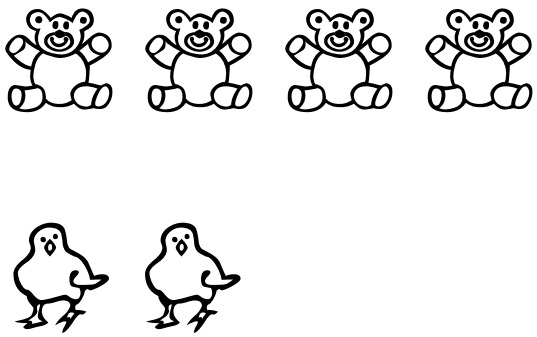

Color a box on the graph for each object.
Circle the group that has the most.

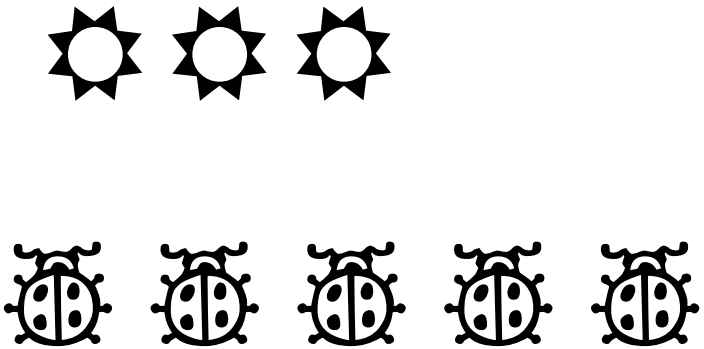

Color a box on the graph for each object.
Circle the group that has the most.

Ask each person at your table which animal they like the best. Color in one square on the graph for each vote. Then circle the item that had the most votes. Label the animals.

_____

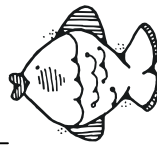

_____

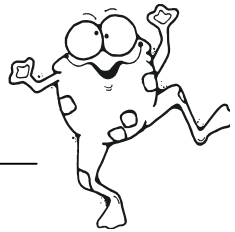

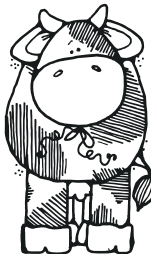

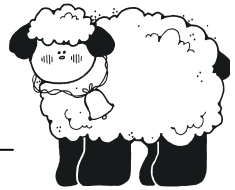

Ask each person at your table which animal they like the best. Color in one square on the graph for each vote. Then circle the item that had the most votes. Label the animals.

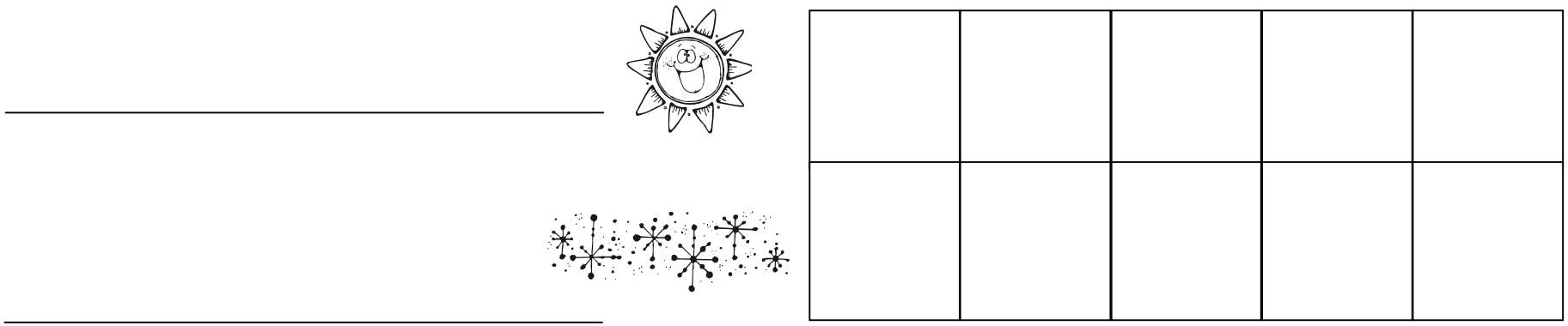

Ask each person at your table which season (summer/winter) they like the best. Color in one square on the graph for each vote. Then circle the item that had the most votes. Label the seasons.

Ask each person at your table which holiday (Halloween/Valentines) they like the best. Color in one square on the graph for each vote. Then circle the item that had the most votes. Label the holidays.

_____

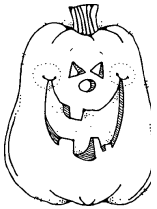

_____

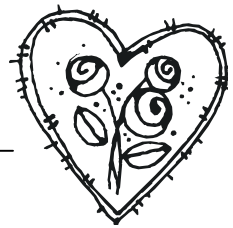

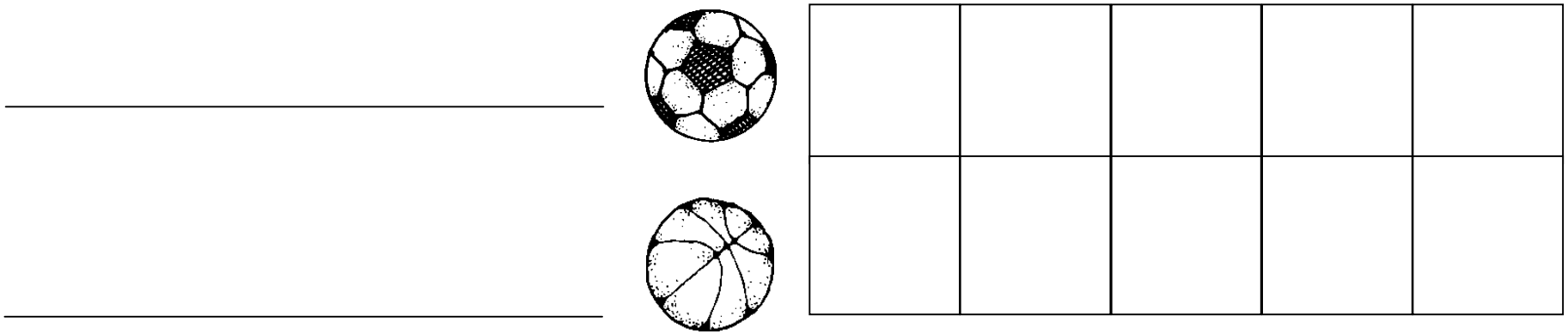

Ask each person at your table which sport they like the best. Color in one square on the graph for each vote. Then circle the item that had the most votes. Label the sports.

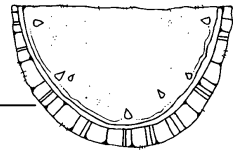

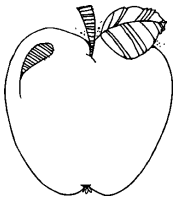

Ask each person at your table which fruit they like the best. Color in one square on the graph for each vote. Then circle the item that had the most votes. Label the fruits.

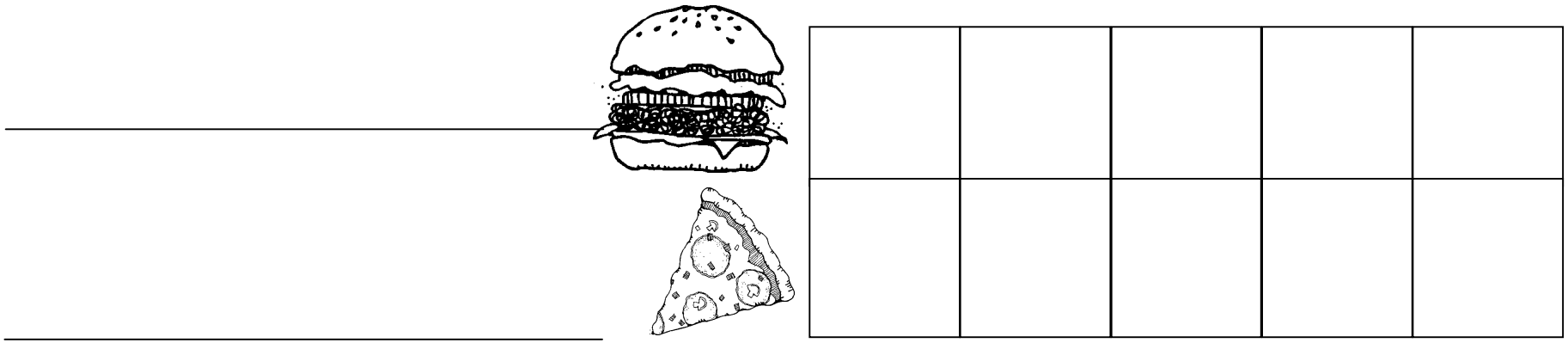

Ask each person at your table which food they like the best. Color in one square on the graph for each vote. Then circle the item that had the most votes. Label the foods.